ACADEMIC YEAR

2023-2024

ICT TOOLS FOR EFFECTIVE TEACHING LEARNING PROCESS

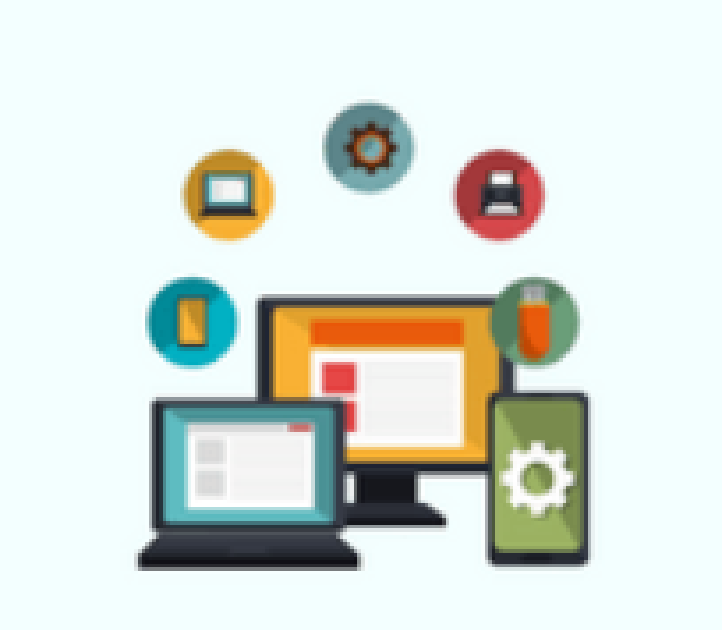

DEPARTMENT OF CIVIL ENGINEERING

ACADEMIC YEAR

2023-2024

KINGS COLLEGE OF ENGINEERING

Recognised under 2(f) & 12(B) of UGC
Approved by AICTE, New Delhi.
Affiliated to Anna University, Chennai.

DEPARTMENT OF CIVIL ENGINEERING

ACADEMIC YEAR 2023-2024

ICT TOOLS

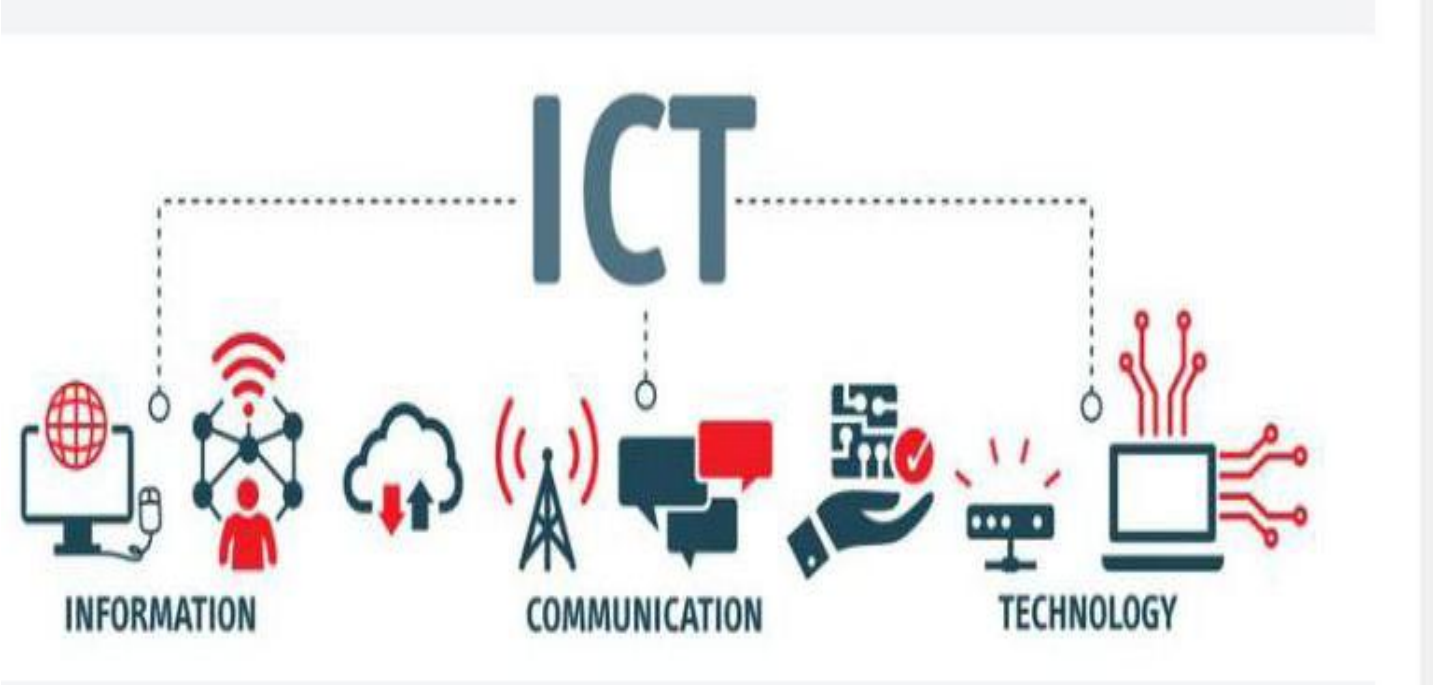

Inbox (1) - arunkannan.civil@king | Quizalize - Save time with perso

app.quizalize.com/planner/R3JvdXA6ZWJhMTAxYzQtYmFlMy00MmRhLWFlNzItZGJkMzcwZDg0MGNi

My Classes | Resources | My Library | Create | Search Resources... | Resources | GO PREMIUM! | Arun Kannan Basic

My Classes

- IV Year Civil (202...
- My first class
  - Activities
  - Mastery
  - Gradebook
  - Members

Activities for My first class

CLASS CODE ajf6296 | Duplicate class | Copy class URL

CE3502 - STRUCTURAL ANALYSIS I - PCE ACTIVITY (Preview)
Played in class
Analyze 20 results

CE8701/ESTIMATION COSTING AND VALUATION ENGINEERING (Preview)
Homework deadline was Sep 27, 2022
Analyze 20 results

CE8005 / APCE - PCE ACTIVITY 1 (Preview)
Played in class
Analyze 21 results

Inbox (1) - arunkannan.civil@kin | Quizalize - Save time with perso

app.quizalize.com/dash/R3JvdXA6ZWJhMTAxYzQtYmFlMy00MmRhLWFlNzItZGJkMzcwZDg0MGNi/activity/QWN0aXZpdHk6Nzk0MjBlOGQtNjE3MC00YjM4LThjMz...

Improvements

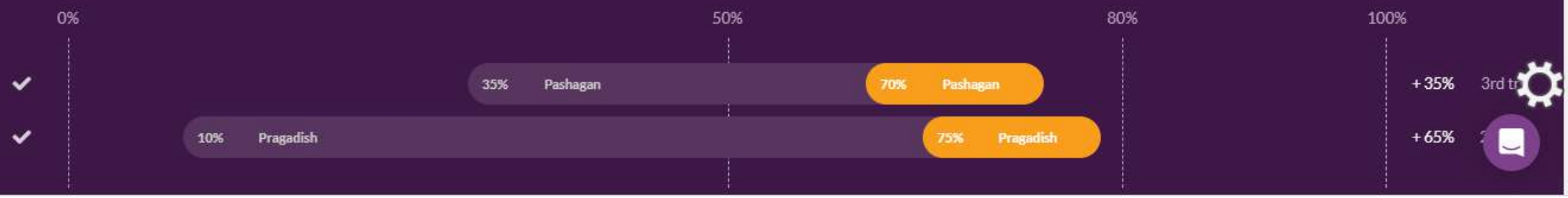

in CE3502 - STRUCTURAL ANALYSIS I - PCE ACTIVITY

Improvements over multiple tries | Compare with another quiz

My first class improved **50%** overall

22.5% 1st try → 72.5% last try

Inbox (1) - arunkannan.civil@king | Quizalize - Save time with perso

app.quizalize.com/dash/R3JvdXA6ZWJhMTAxYzQtYmFlMy00MmRhLWFlNzItZGJkMzcwZDg0MGNi/activity/QWN0aXZpdHk6Nzk0MjBlOGQtNjE3MC00YjM4LT...

Results Table

Attempt | All | Highest first | /20

Completed

			Which of the followi...	In the theory of plast...	Which of the following	Clapeyron's three m...	For a beam, if funda...	The number of comp...	Which structure will pe	The deflection at any p	Number of unknown ir	The number of reacti...	A single rolling load B...	The number of reacti...	In structural analysis ...	Which of the following	Which of the following	Which of the following	The shape factor of r...	The fixed support in a r	If there are m unknow	Which of the following
Attempt #2	Pragadish	15/20	✓	✓	✗	✓	✓	✓	✓	✓	✗	✗	✓	✓	✓	✓	✗	✓	✓	✗	✓	✓
Attempt #9	Pragadish	15/20	✓	✓	✓	✓	✗	✓	✗	✓	✗	✗	✓	✓	✗	✓	✓	✓	✓	✓	✓	✓
Attempt #3	Pachagan	14/20	✓	✗	✓	✗	✓	✓	✓	✗	✓	✓	✗	✓	✗	✓	✗	✓	✓	✓	✓	✓
Attempt #1	Sara	14/20	✓	✓	✗	✗	✓	✗	✓	✓	✗	✗	✓	✗	✓	✓	✓	✓	✓	✓	✓	✓
Attempt #2	Manikkaraj	13/20	✓	✓	✗	✓	✓	✓	✓	✗	✗	✓	✓	✗	✗	✓	✗	✓	✓	✗	✓	✓
Attempt #2	Pachagan	13/20	✗	✓	✗	✓	✗	✓	✗	✓	✗	✓	✓	✓	✓	✓	✓	✓	✓	✗	✓	✗
Attempt #1	Naaviniyaa	13/20	✗	✓	✓	✓	✗	✓	✗	✓	✓	✓	✗	✗	✓	✓	✓	✗	✗	✓	✓	✓
Attempt #1	J.MOHAMED ...	13/20	✗	✓	✓	✗	✗	✗	✓	✓	✓	✓	✓	✗	✗	✗	✓	✓	✓	✓	✓	✓
Attempt #1	Akalya	12/20	✓	✗	✗	✗	✗	✓	✗	✓	✓	✓	✓	✓	✓	✓	✓	✗	✗	✓	✗	✓
Attempt #1	Surya	12/20	✓	✓	✓	✓	✗	✗	✗	✓	✗	✗	✗	✗	✗	✓	✓	✓	✓	✓	✓	✓
Attempt #1	SARAVANAN	11/20	✗	✗	✓	✗	✓	✓	✗	✗	✗	✓	✗	✗	✓	✓	✓	✓	✓	✗	✓	✓
Attempt #1	ARUNKUMAR...	11/20	✗	✗	✗	✗	✓	✗	✗	✗	✓	✓	✗	✓	✓	✓	✗	✓	✓	✓	✓	✓

12:28
22-09-2023

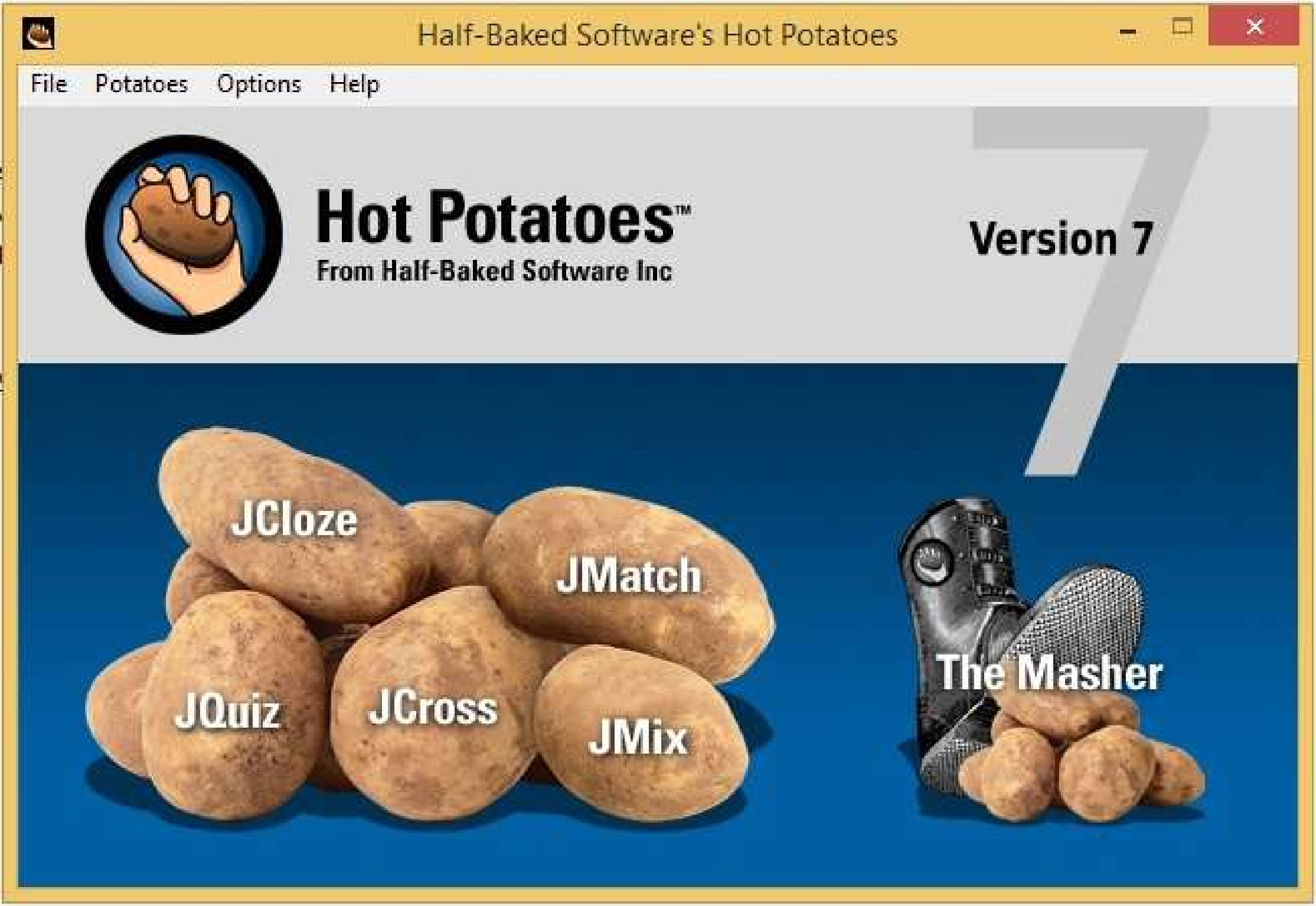
Half-Baked Software's Hot Potatoes
File
Potatoes
Options
Help
Hot Potatoes™
From Half-Baked Software Inc
Version 7
JCloze
JMatch
JQuiz
JCross
JMix
The Masher

DEPARTMENT OF CIVIL ENGINEERING

ACADEMIC YEAR 2023-2024 (ODD SEM)

CE3502 - STRUCTURAL ANALYSIS I - PCE ACTIVITY

STUDENT NAME :

ROLL No :

Crossword

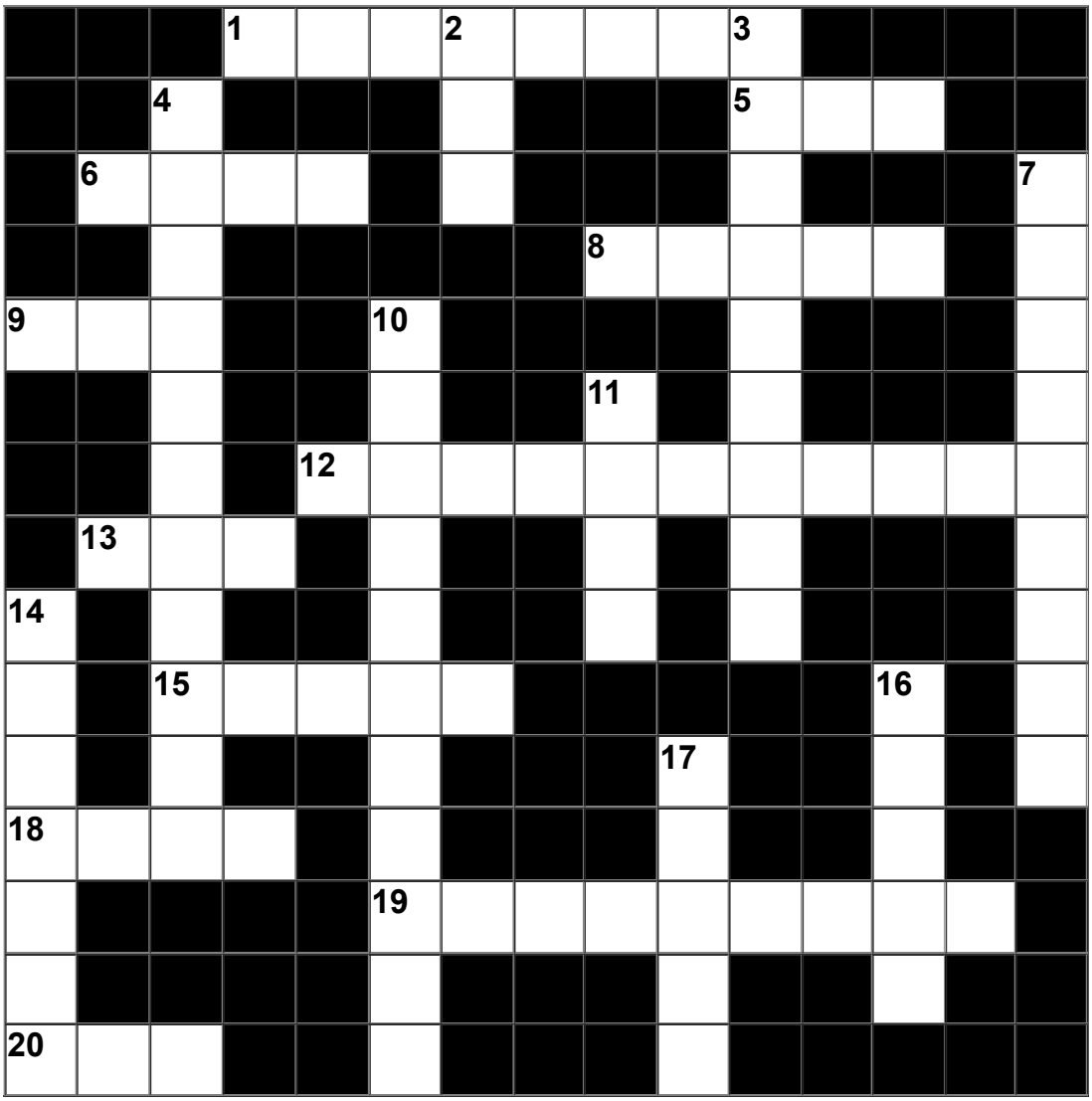

Across:

1 A truss formed by joining two or more simple trusses is called _____ Truss

5 Fixed _____ moments are required for solving slope deflection equations

6 Moment at a hinge will be equal to _____

8 Concentrated load is also known as _____ load

9 The degree of freedom of space roller joint is _____

12 _____ is the simplest element of a space truss.

13 Hinge support is also known as _____ support.

15 Truss members carry _____ load

18 In a beam, slope value will be _____ at the free end.

19 If "n" is not equal to 2j-3, then the frame is called as _____ frame.

20 In general ____ equilibrium equations are needed to solve each joint of a truss.

Down:

2 For UDl, loads are measured in load _____ length

3 If n < 2j-3, then the frame is called as _____ frame.

4 If the equllibrium conditions are enough to analyze a structure, then it is said to be statically _____

7 If n > 2j-3, then the frame is called as _____ frame.

10 If a beam extends beyond its support, then it is called as _____ beam.

11 The type of joints used in space truss are _____ and Socket Joint.

14 If n = 2j-3, then the frame is called as _____ frame.

16 _____wise moments are positive.

17 The number of independent equations to be satisfied for static equilibrium of a plane structure is _____

JCross: D:\Arun K\ODD SEM 2023-24\CE3502 - SA I\PCE\SA 1 Crossword.jcw

File Edit Insert Manage Grid Options Help

Title

CE3502 - STRUCTURAL ANALYSIS I

Add Clues

			C	O	M	P	O	U	N	D									
		D				E				E	N	D							
	Z	E	R	O		R				F				R					
		T						P	O	I	N	T		E					
O	N	E			O					C				D					
		R			V			B		I				U					
		M		T	E	T	R	A	H	E	D	R	O	N					
	P	I	N		R			L		N				T					
P		N			H			L		T				A					
E		A	X	I	A	L						C		N					
R		T			N				T			L		T					
F	R	E	E		G				H			O							
E					I	M	P	E	R	F	E	C	T						
C					N				E			K							
T	W	O			G				E										

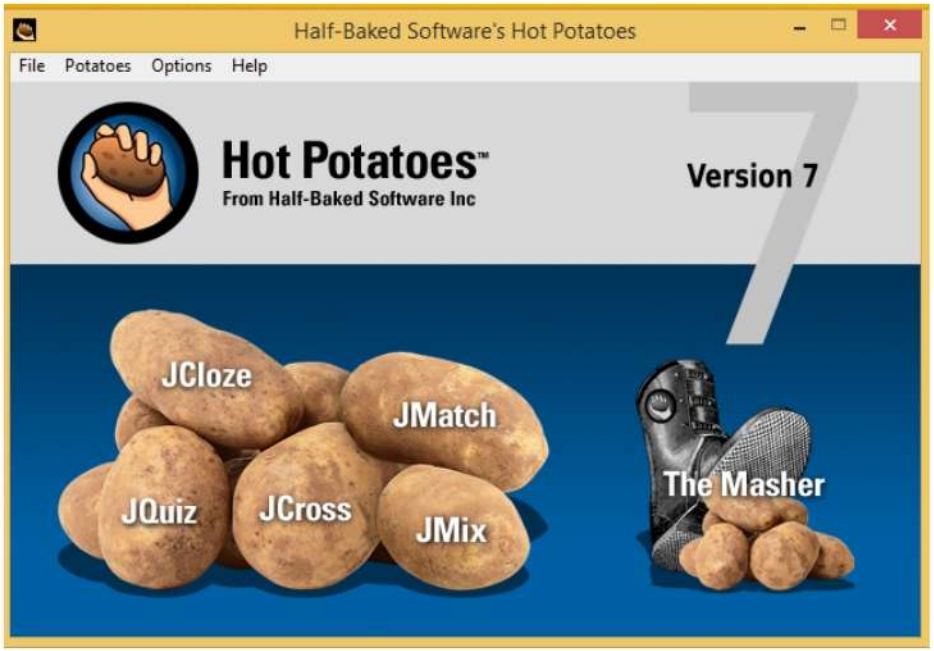

Create your crossword in this grid

Config: english7.cfg

Grid size: 15 x 15

GO PREMIUM!

Arun Kannan
Basic

CE3602 - STRUCTURAL ANALYSIS II - PCE ACTIVITY

Quiz by Arun Kannan

In Your Library

Feel free to use or edit the questions

includes Teacher and Student dashboards

Measure skills
from any curriculum

Tag the questions with any skills you have. Your dashboard will track each student's mastery of each skill.

Share

Lock quiz

Make private

Delete

Score 0

Q 2/20

Score 0

Q 3/20

Beam having more than two supports is called as _____ beam.

60

Continuous beam

fixed

cantilever

simply supported

Play as a student
to try out the quiz

Edit questions
to suit your class

20 questions

Show answers

1

60 sec

Q. Point load is also known as _____ load.

- udl
- Concentrated load
- uvl
- moving

2

60 sec

Q. Beam having more than two supports is called as _____ beam.

- Continuous beam

3 60 sec

Q. Beam with one end fixed and other end free is _____

- continuous
- Fixed
- Simply supported
- Cantilever

4 60 sec

Q. Hinged support has _____ reactions.

- 1
- 0
- 2
- 3

5 60 sec

Q. An influence line is a _____ drawn for beam or truss.

- None of the above
- Portrait
- image
- Graph

6 60 sec

Q. What will be the shape of ILD curve for vertical reaction at point A?

- Stright line
- Triangular
- Parabolic
- Circular

7 60 sec

Q. ILD stands for _____ line diagram

- Influence
- Integrated
- Internal
- None of the above

8 60 sec

Q. Trusses are also termed as _____.

- Frames
- None of the above
- Beams
- Columns

9 60 sec

Q. Roller support has _____ reaction.

- Horizontal
- Vertical
- None of the above

10 60 sec

Q. B.M at hinged support in a beam is _____

- 1
- 2
- 3
- Zero

11 60 sec

Q. Which of the following structural loads are not applied commonly to a building?

- Rain load
- Wind load
- Dead load
- Live load

12 60 sec

Q. Which of the following is statically determinate structure?

- Two hinged arch
- Double Overhanging beam
- Continuous beam
- Fixed beam

13 60 sec

Q. Which of the following material is not used in making trusses?

- Wood struts
- Concrete
- Metal Bars
- Channel

14 60 sec

Q. Which structure will perform better during earthquake?

- None of the above
- Statically indeterminate
- Statically determinate
- Depends upon magnitude of earthquake

15 60 sec

Q. Which of the following is carried by truss members?

- Axial load
- Bending load
- Flexural load
- Shear load

16 60 sec

Q. Which of the following methods for solving indeterminate structures are easiest for computational purposes?

- Method of consistent deformation
- Displacement method
- Force method
- Moment area method

GO PREMIUM!

- Roller support
- Fixed support
- Free end
- Hinged support

18 60 sec

Q. Centroid is the ratio of _____ by Force.

- None of the above
- Resultant
- Moment
- load

19 60 sec

Q. Fixed support has _____ reactions.

- 0
- 3
- 2
- 1

20 60 sec

Q. If equillibrium equations are enough to solve a structure, then it is called as _____ structure.

- Determinate
- Indeterminate
- None of the above
- Independent

Play as a student
to try out the quiz

Edit questions
to suit your class

Give this quiz to

My first class

in class

as homework

as an exam

Give to class as a Classic Quiz

as a printed PDF

NAME:_____

ROLL NO:_____

DATE:_____

DEPARTMENT OF CIVIL ENGINEERING

ACADEMIC YEAR 2023-2024 (EVEN SEM)

CE3602 – STRUCTURAL ANALYSIS II – PCE ACTIVITY

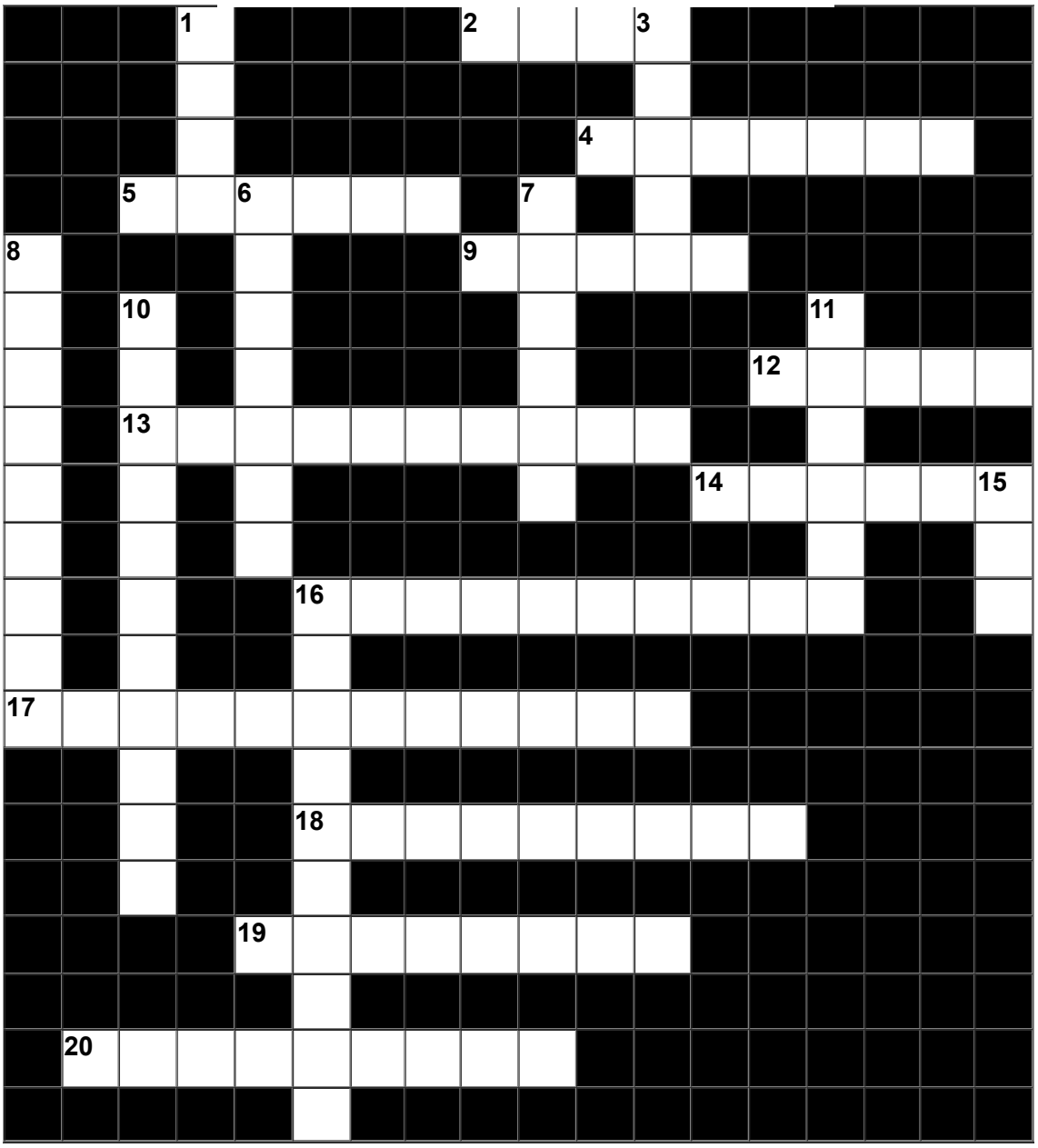

Across:

2 For drawing ILD, _____ load is assumed

4 Cantilever beam supported at the free end end is called _____ cantilever beam.

5 Influence lines are very helpful in determining the force componenents due to _____ loads.

9 Beams with both ends are fixed is called as _____ beam.

12 An influence line is a _____ drawn for beam or truss.

13 What will be the shape of ILD curve for vertical reaction at point A?

14 Centroid is the ratio of _____ by Force.

16 Beam having more than two supports is called as _____ beam.

17 Point load is also known as _____ load.

18 ILD stands for _____ line diagram

19 Roller support has _____ reaction.

20 Shear _____ should be calculated to fix the position of moving loads in ILD.

Down:

1 B.M at hinged support in a beam is _____

3 Fixed support has _____ reactions.

6 UVL stands for uniformly _____ load.

7 Beam supported on two ends is called _____ supported beam.

8 The shape of BM for an UDL load is _____

10 If equillibrium equations are enough to solve a structure, then it is called as _____ structure.

11 Trusses are also termed as _____.

15 Hinged support has _____ reactions.

16 Beam with one end fixed and other end free is _____

File Edit Insert Manage Grid Options Help

Title

CE3602 - STRUCTURAL ANALYSIS II

Add Clues

			Z					U	N	I	T								
			E								H								
			R							P	R	O	P	P	E	D			
		M	O	V	I	N	G		S		E								
P				A				F	I	X	E	D							
A		D		R					M					F					
R		E		Y					P				G	R	A	P	H		
A		T	R	I	A	N	G	U	L	A	R			A					
B		E		N					Y			M	O	M	E	N	T		
O		R		G										E			W		
L		M			C	O	N	T	I	N	U	O	U	S			O		
I		I			A														
C	O	N	C	E	N	T	R	A	T	E	D								
		A			T														
		T			I	N	F	L	U	E	N	C	E						
		E			L														
				V	E	R	T	I	C	A	L								
					V														
	I	N	C	R	E	M	E	N	T										
					R														

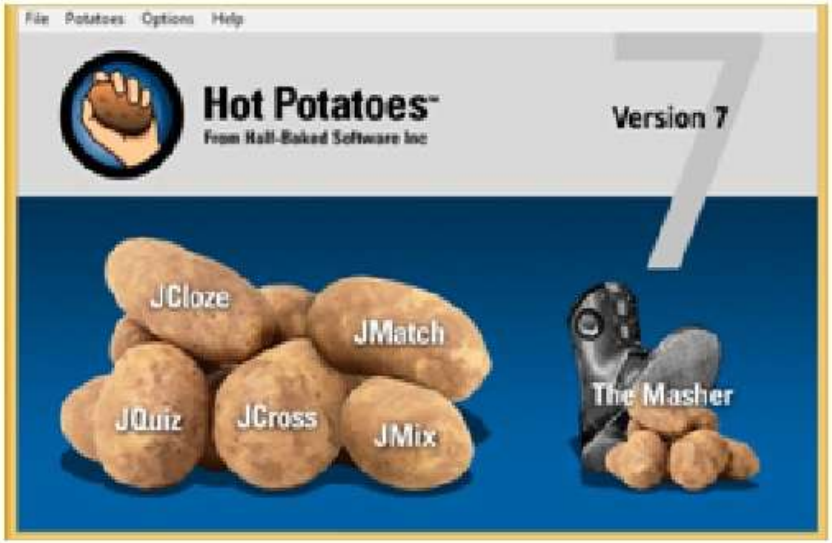

Create your crossword in this grid

Activate Windows
Go to PC settings to activate Windows.

Config: english7.cfg

Grid size: 18 x 20

DEPARTMENT OF COMPUTER SCIENCE AND ENGINEERING

ACADEMIC YEAR 2023 – 2024

ICT TOOLS FOR EFFECTIVE TEACHING LEARNING PROCESS

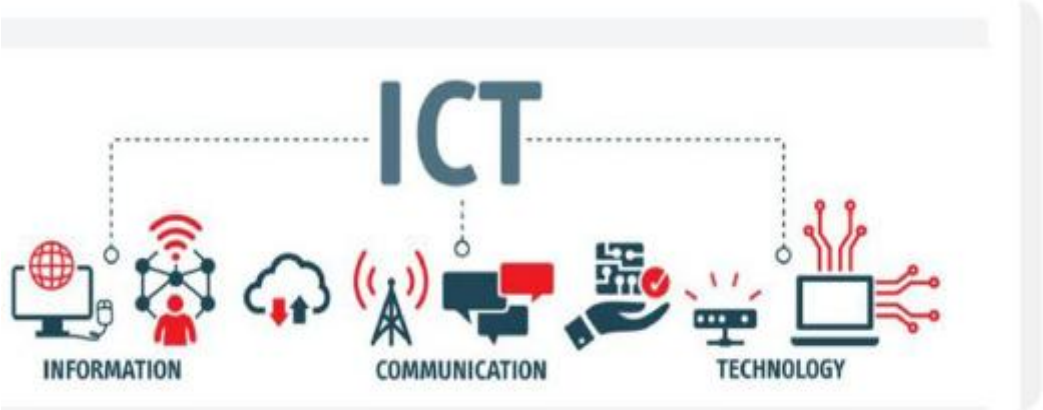

Google Classroom

Object Oriented and Software Engineering

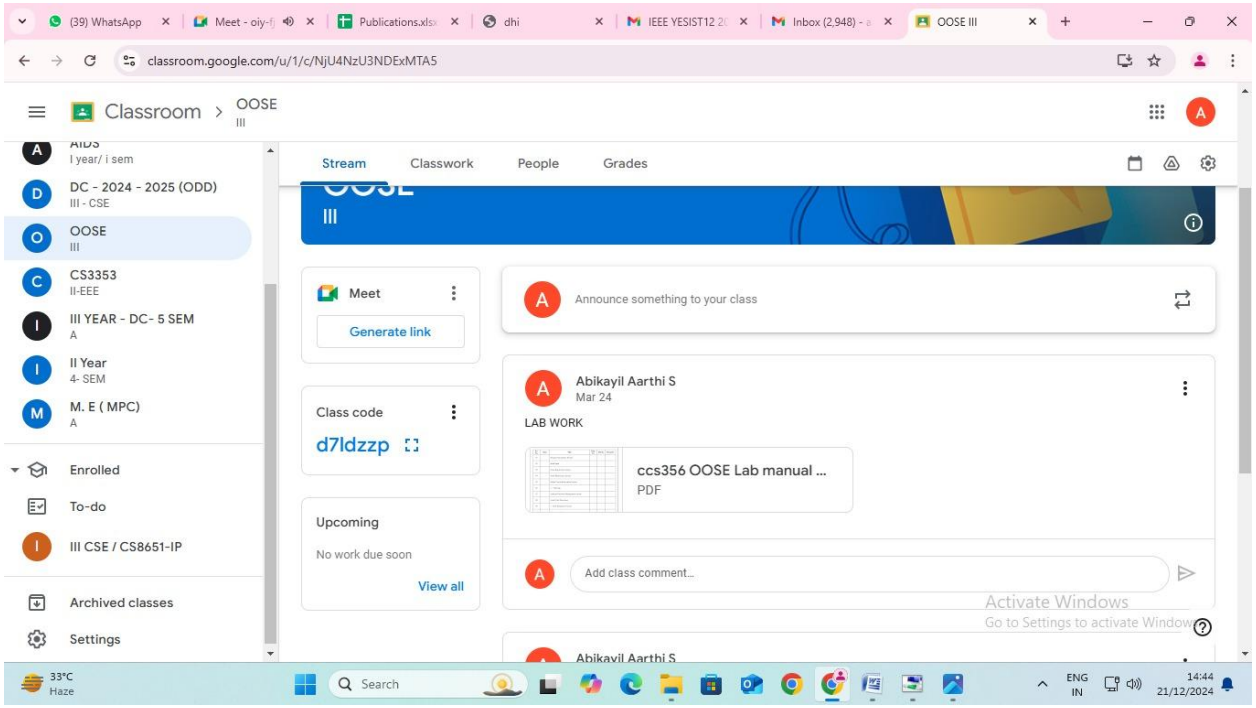

Business Analytics

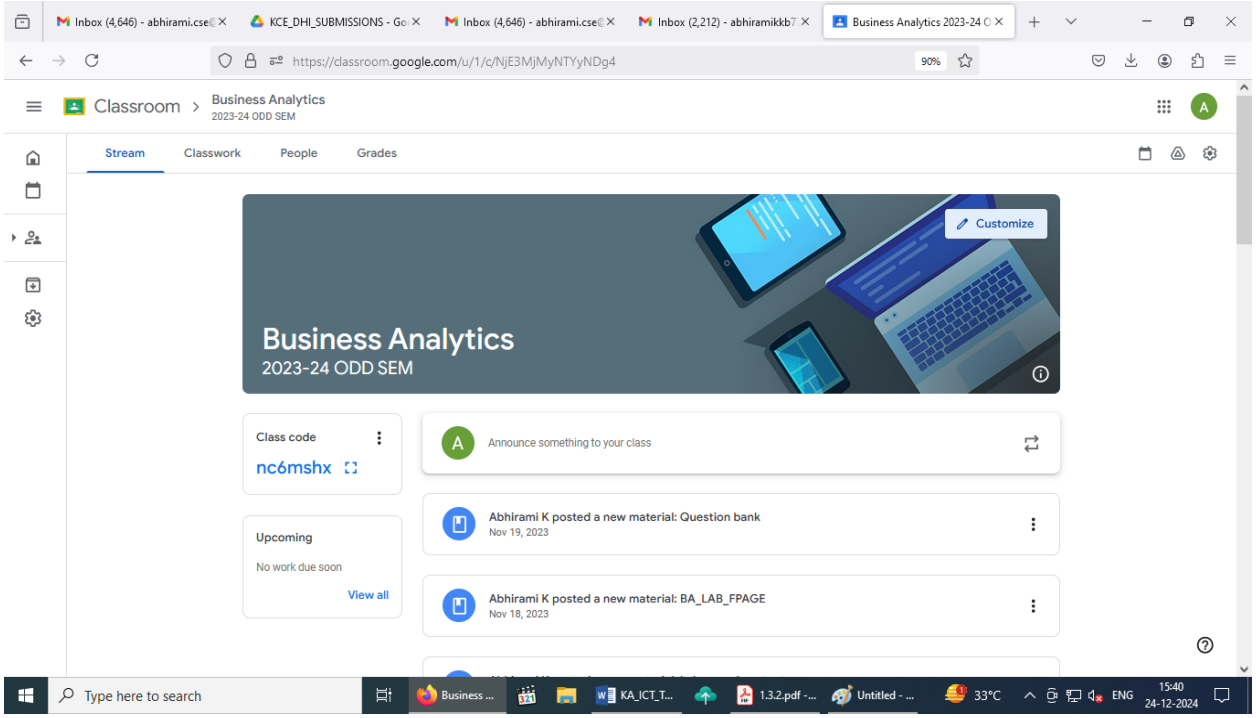

Recommender Systems

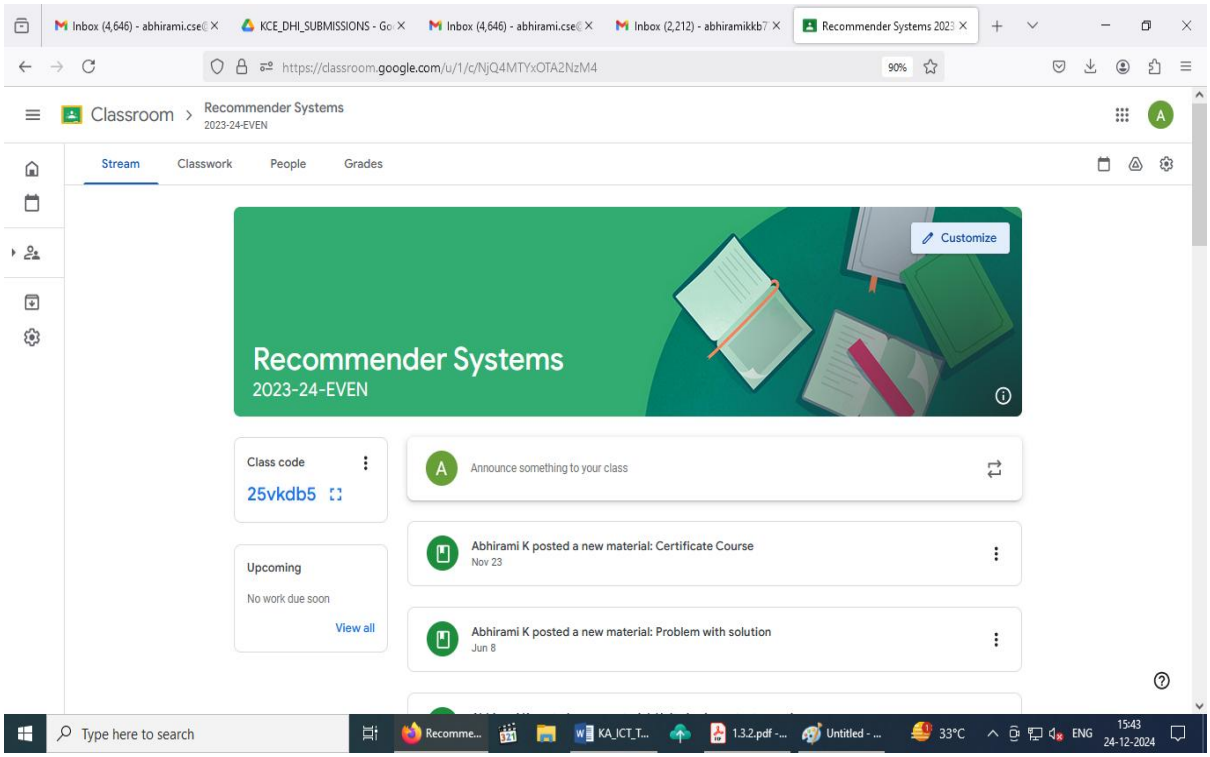

Cloud Computing

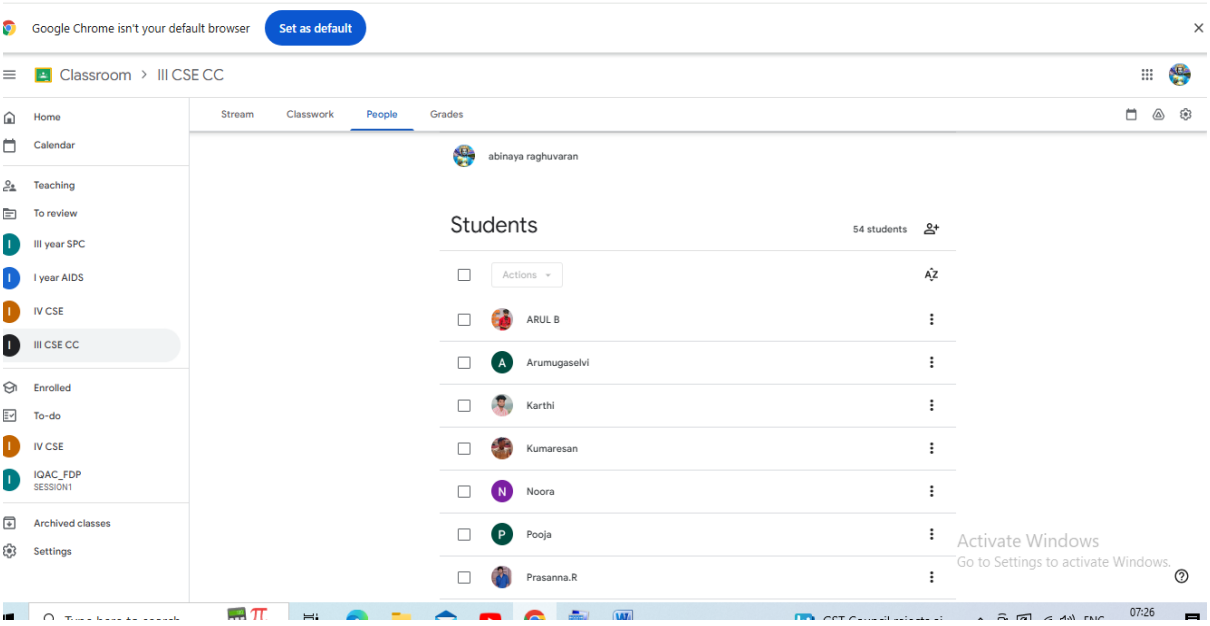

Algorithms

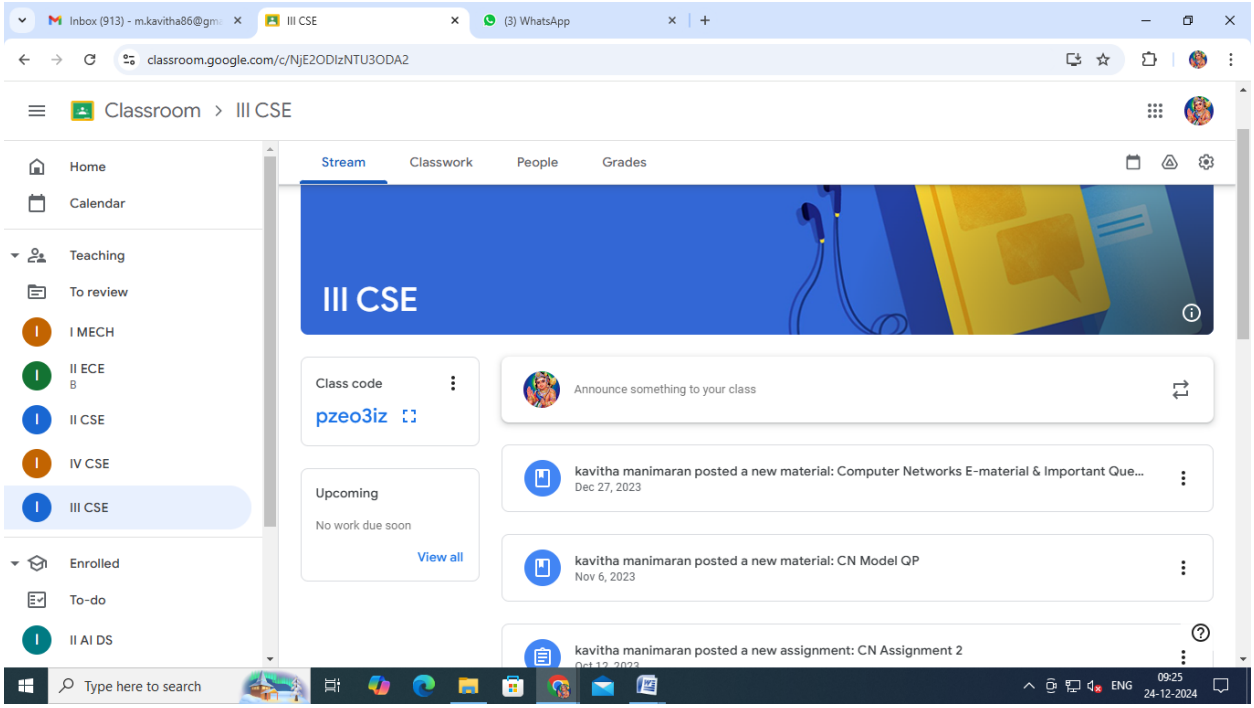

Computer Networks

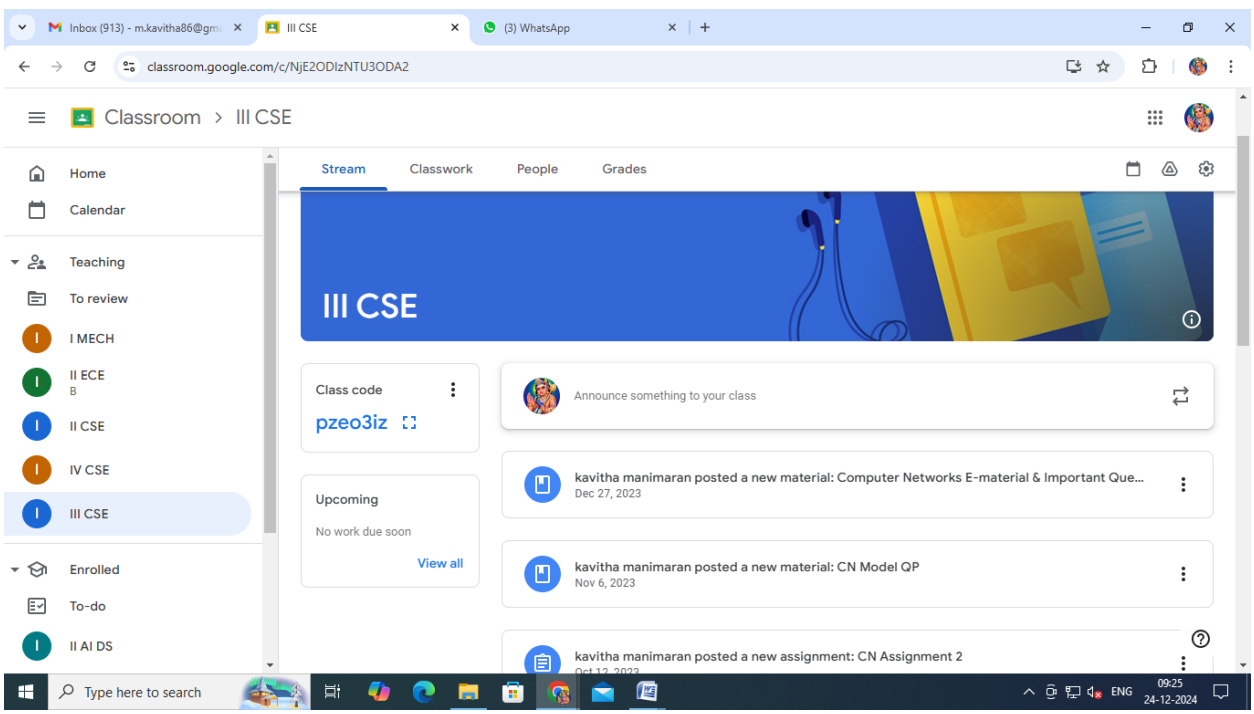

Virtual Lab Sessions

C programming

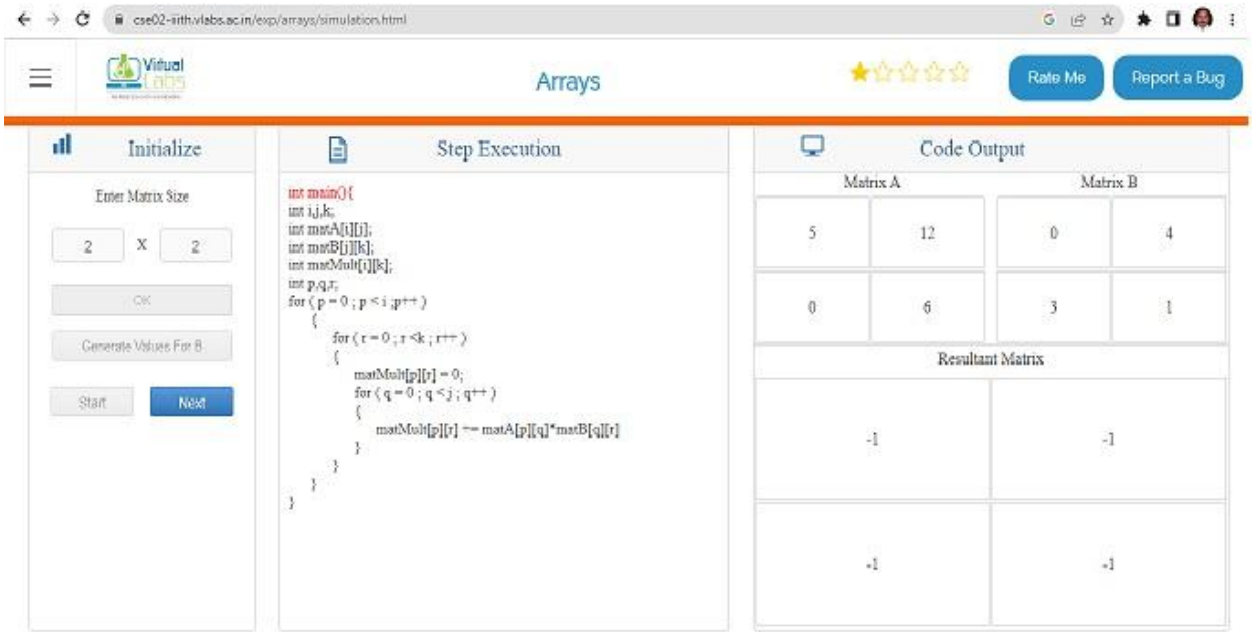

Cryptography and network security

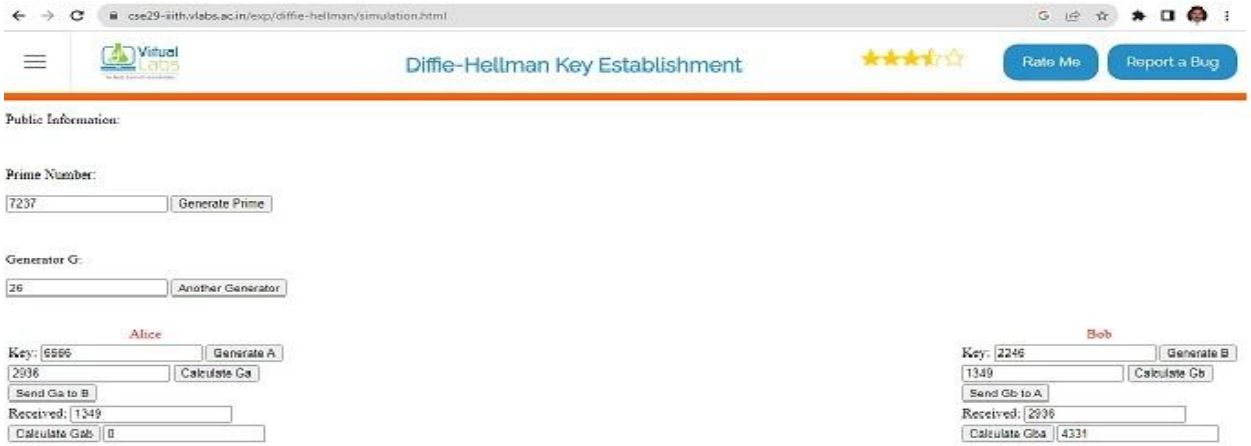

Cloud Computing

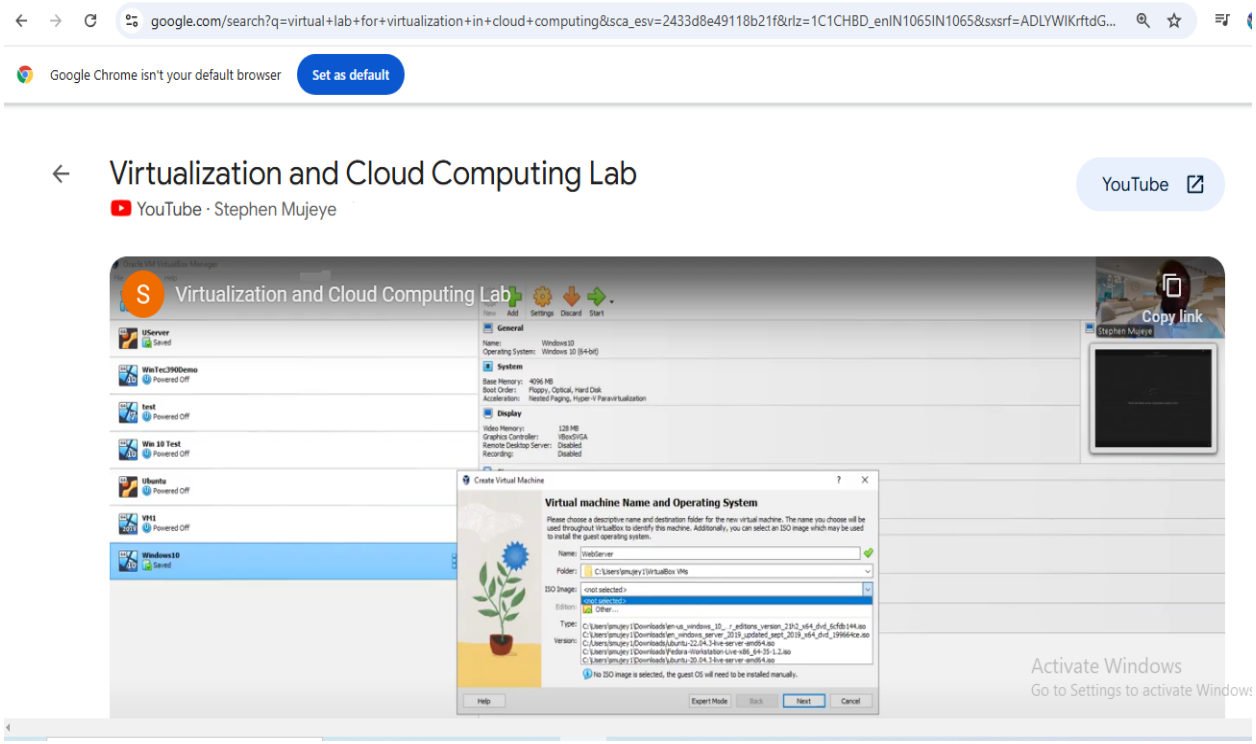

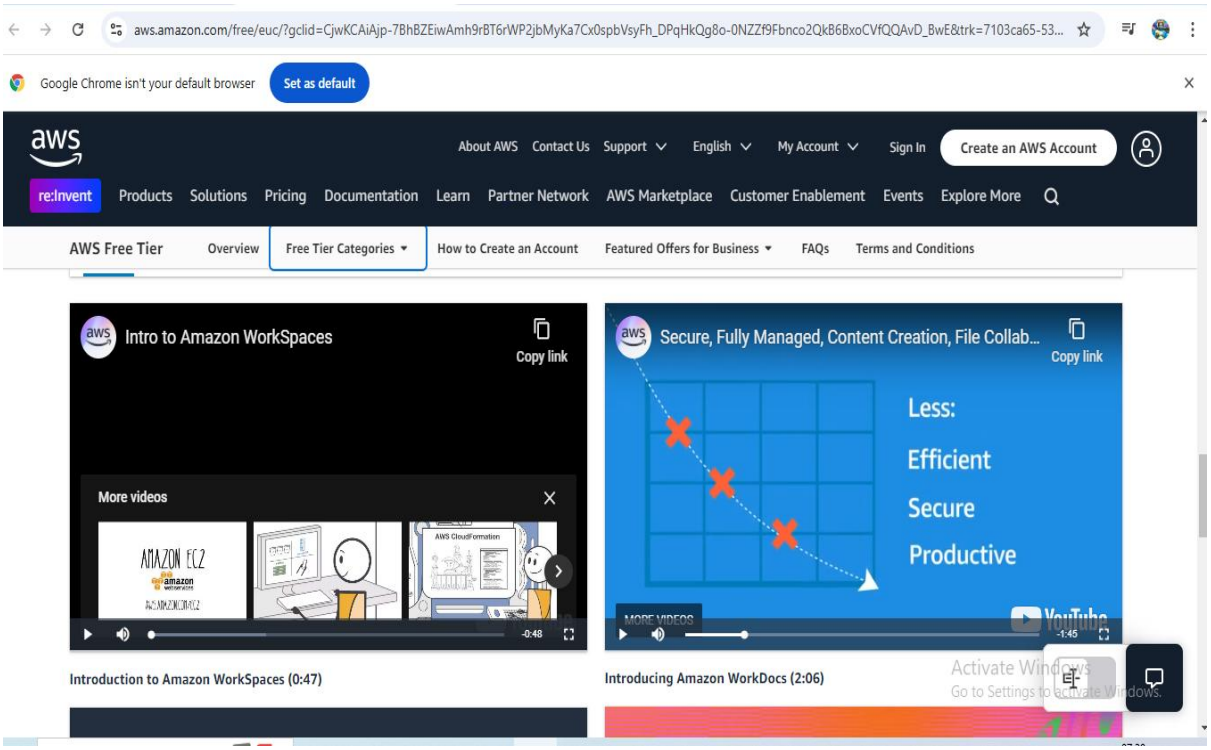

Data Structures

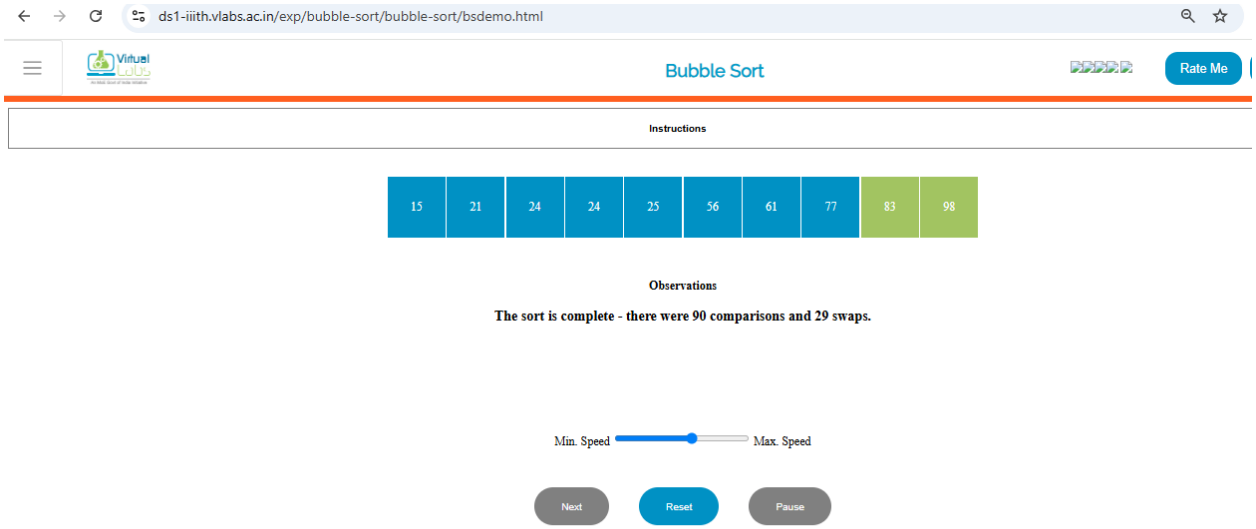

NPTEL session

Data Structures

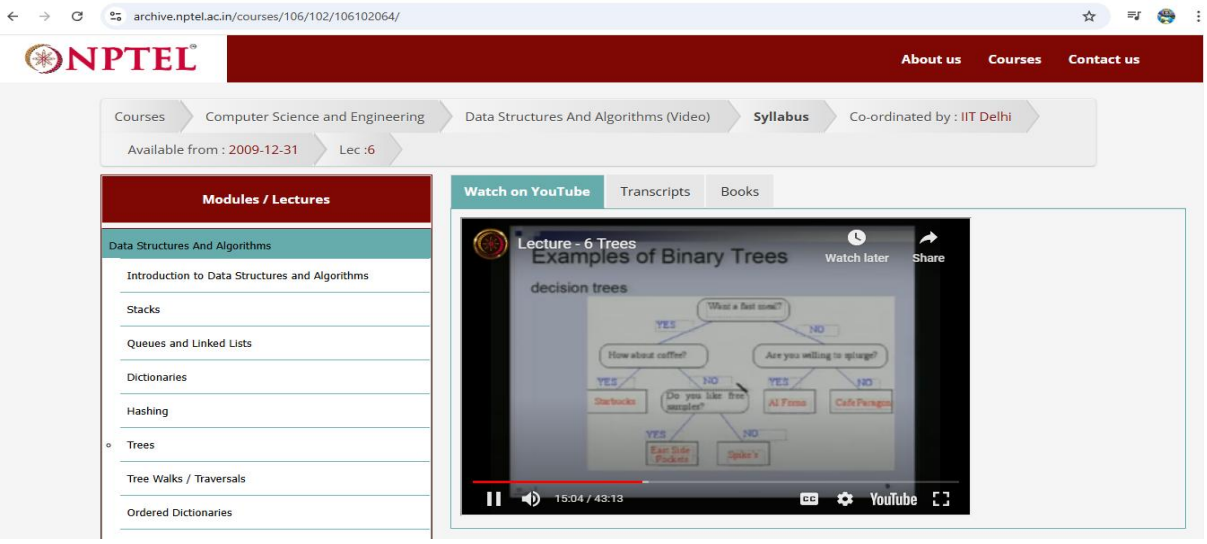

Cloud Computing

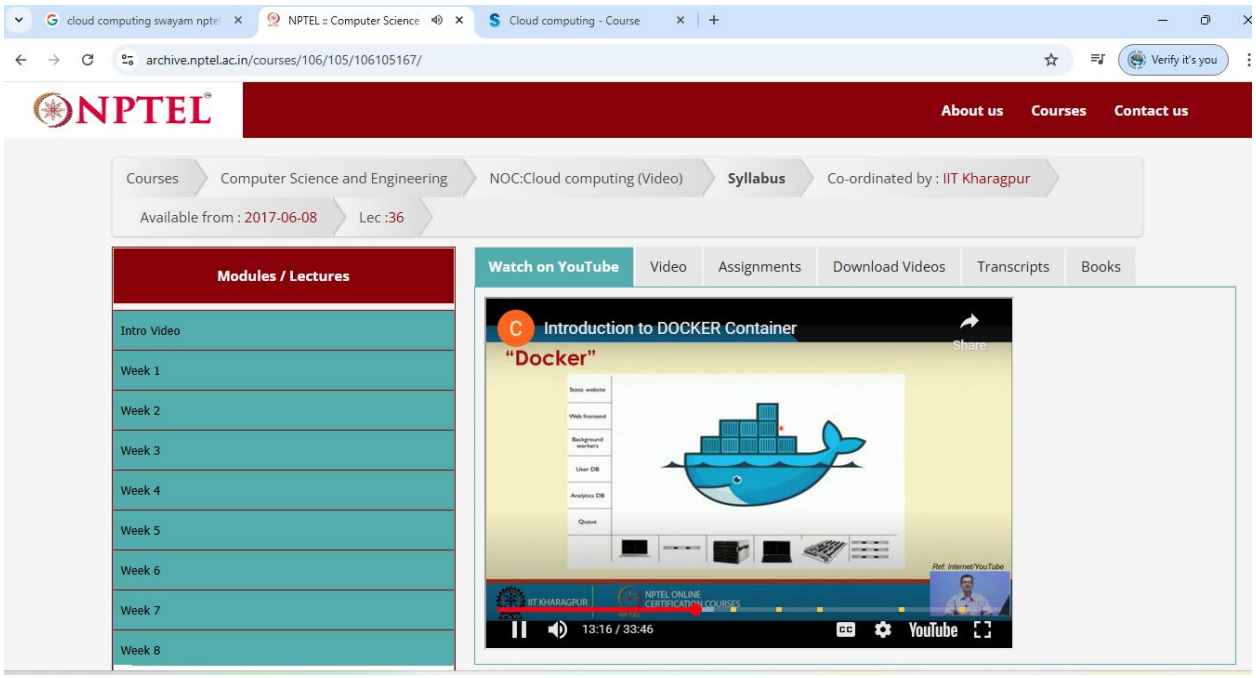

Computer Networks

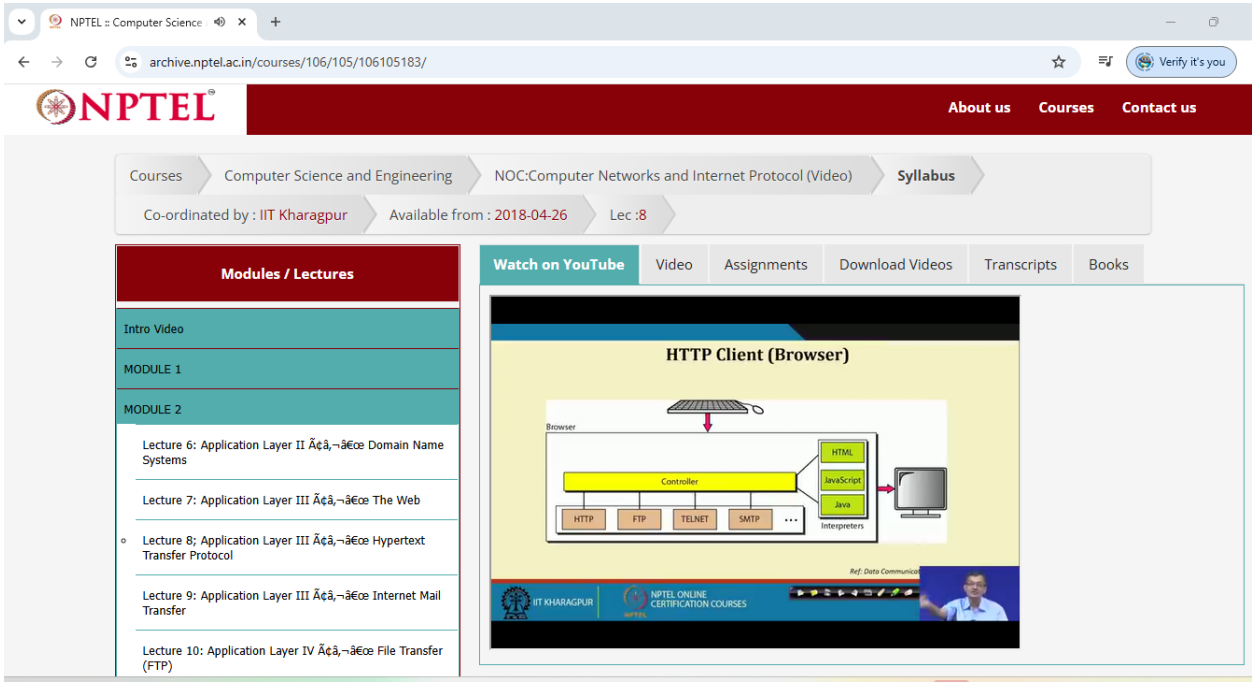

Artificial Intelligence and Machine Learning

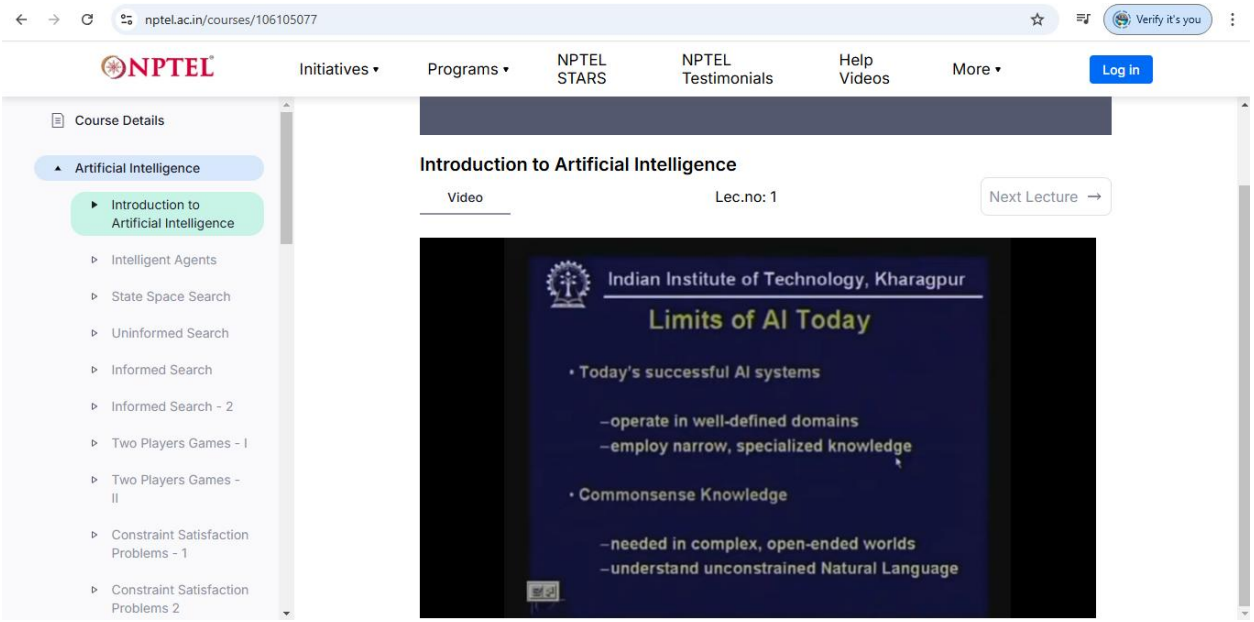

Online Compilers

Problem Solving and Python Programming

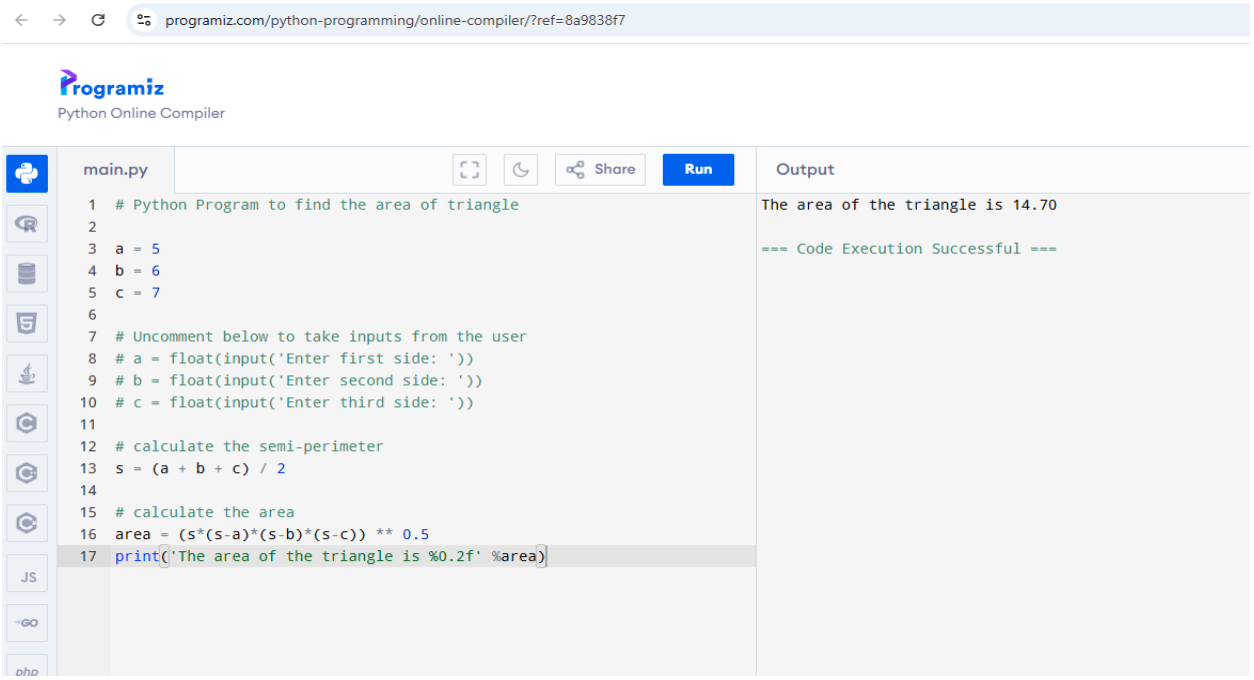

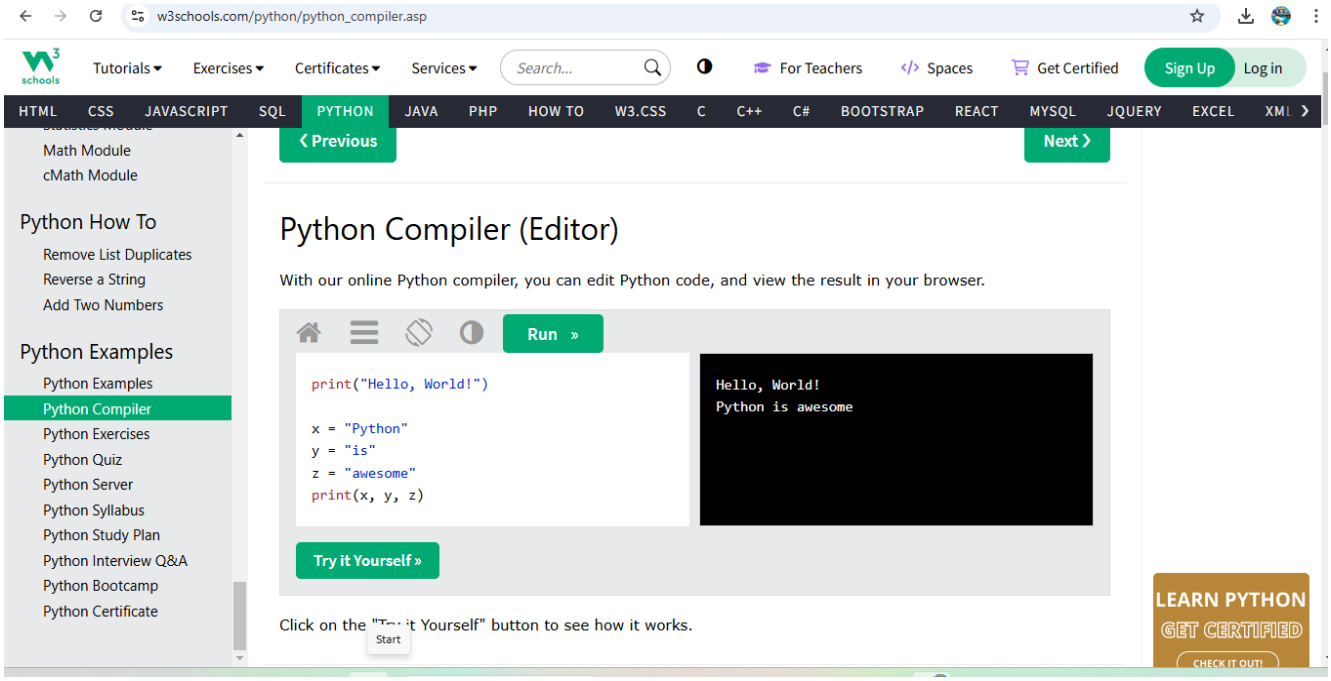

Programming in C

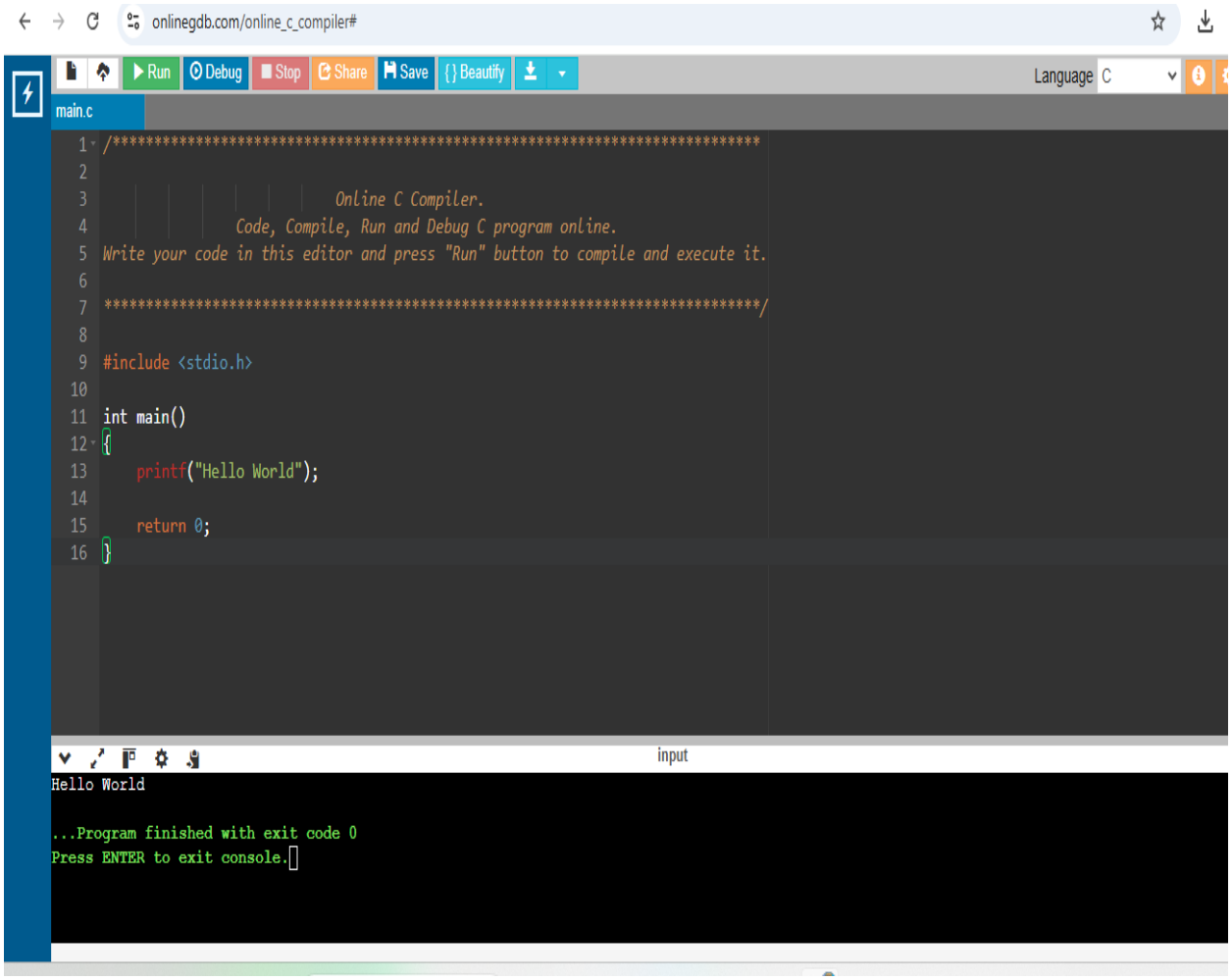

Digital Library Resources

Data Structures

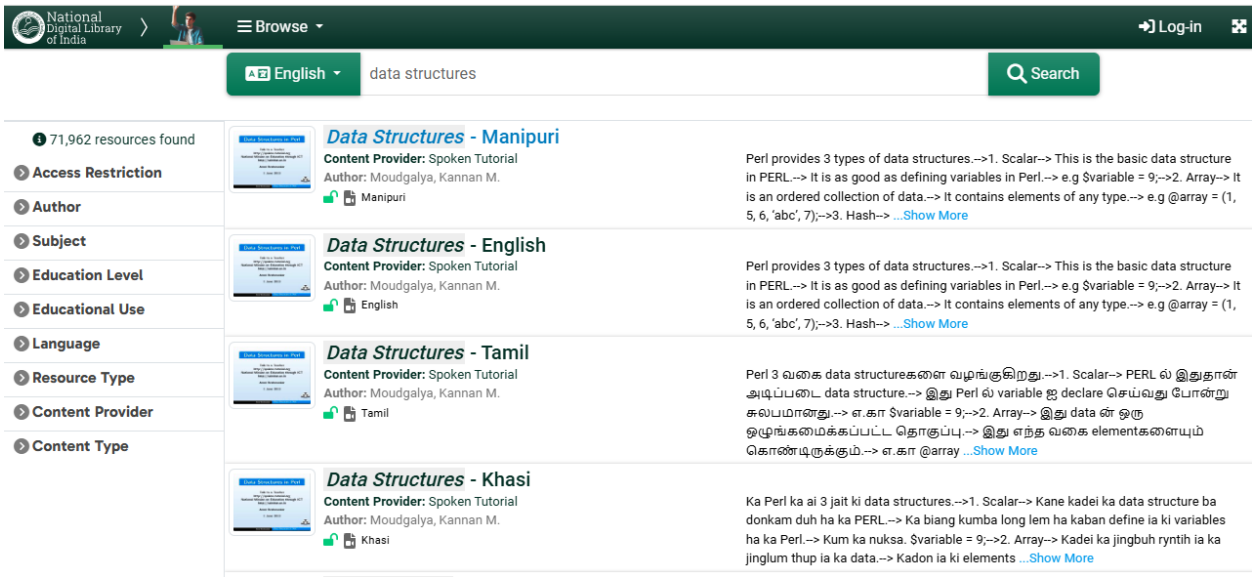

Algorithms

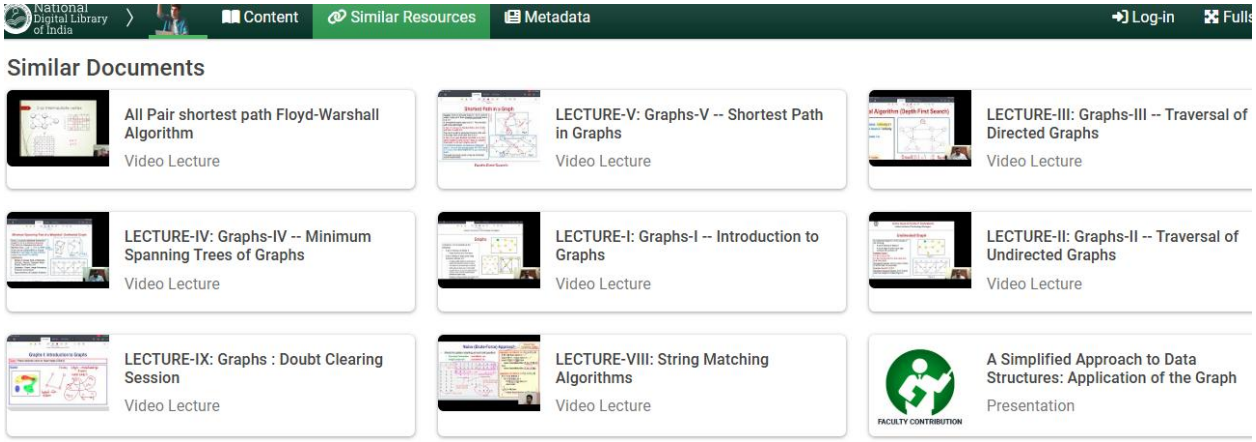

Activities

Crossword

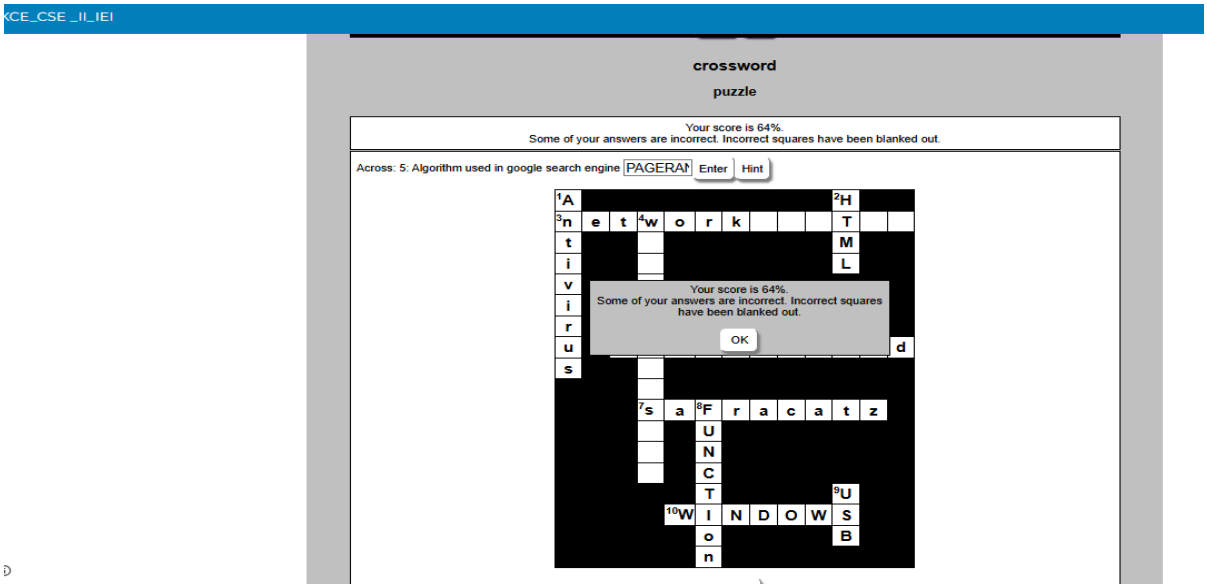

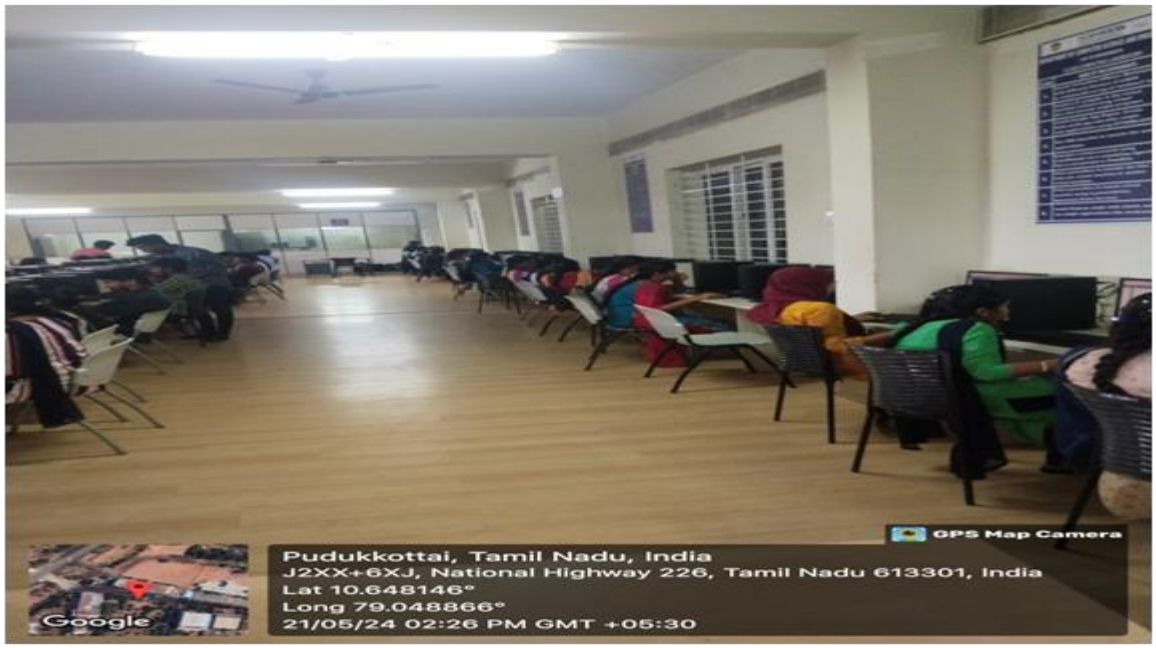

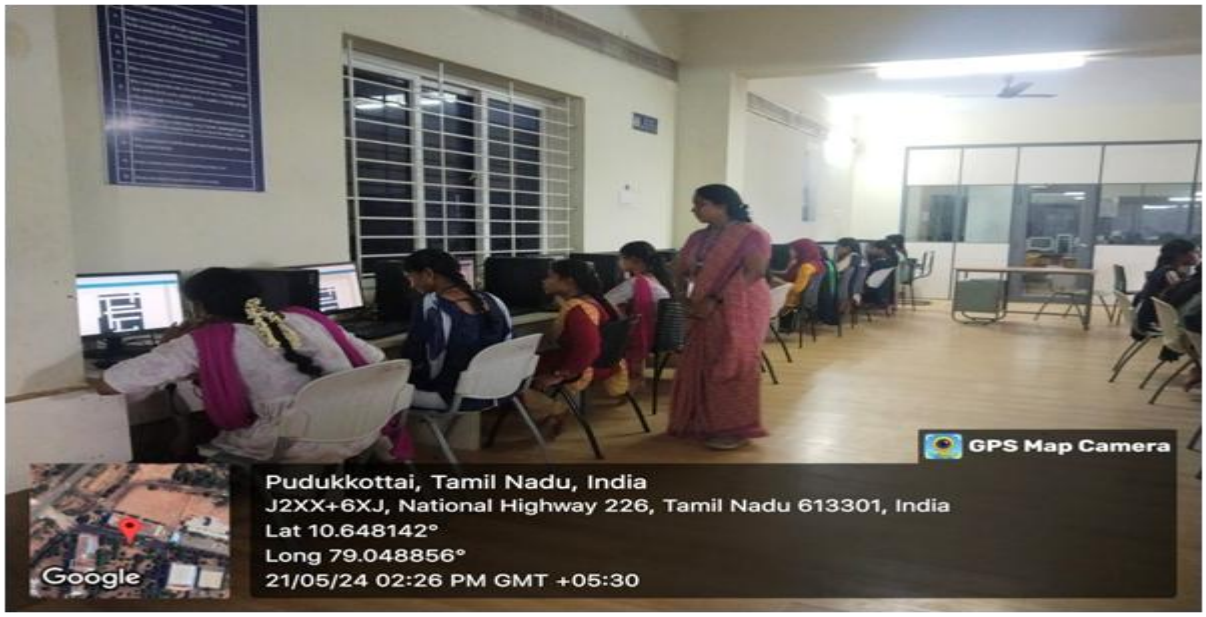

QUIZALIZE TOOL BASED RESPONSE FROM STUDENT

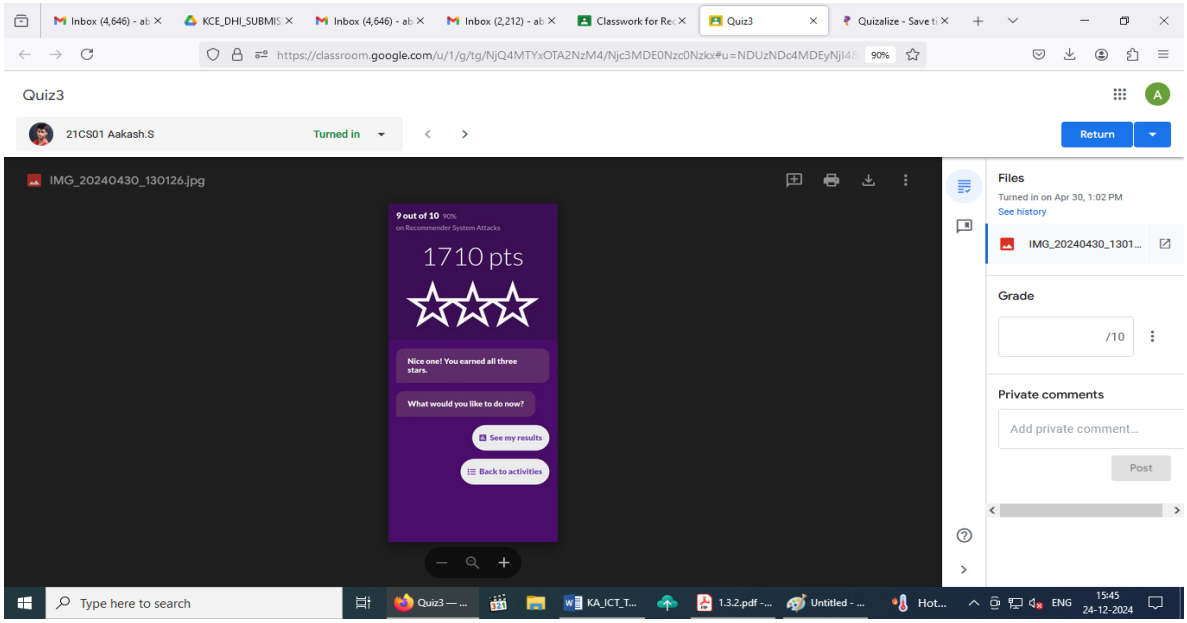

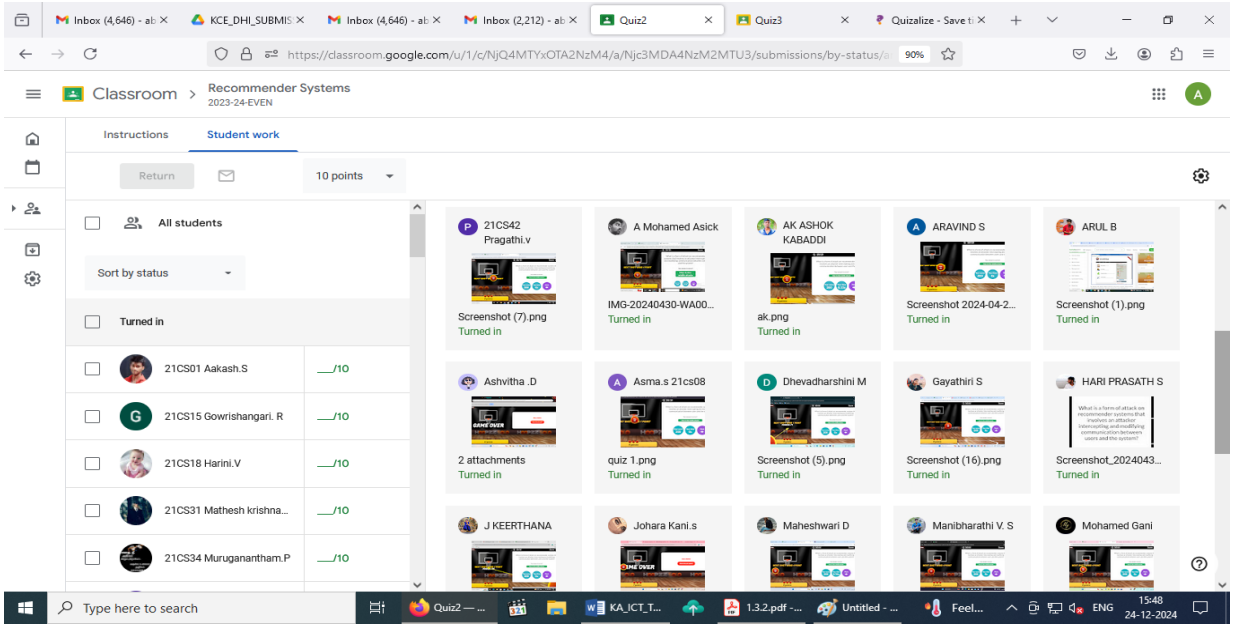
Classroom
Recommender Systems
2023-24-EVEN
Instructions
Student work
Return
10 points
All students
Sort by status
Turned in
21CS01 Aakash.S
21CS15 Gowrishangari. R
21CS18 Harini.V
21CS31 Mathesh krishna...
21CS34 Muruganantham.P
21CS42 Pragathi.v
A Mohamed Asick
AK ASHOK KABADDI
ARAVIND S
ARUL B
Ashvitha .D
Asma.s 21cs08
Dhevadharshini M
Gayathiri S
HARI PRASATH S
J KEERTHANA
Johara Kani.s
Maheshwari D
Manibharathi V. S
Mohamed Gani

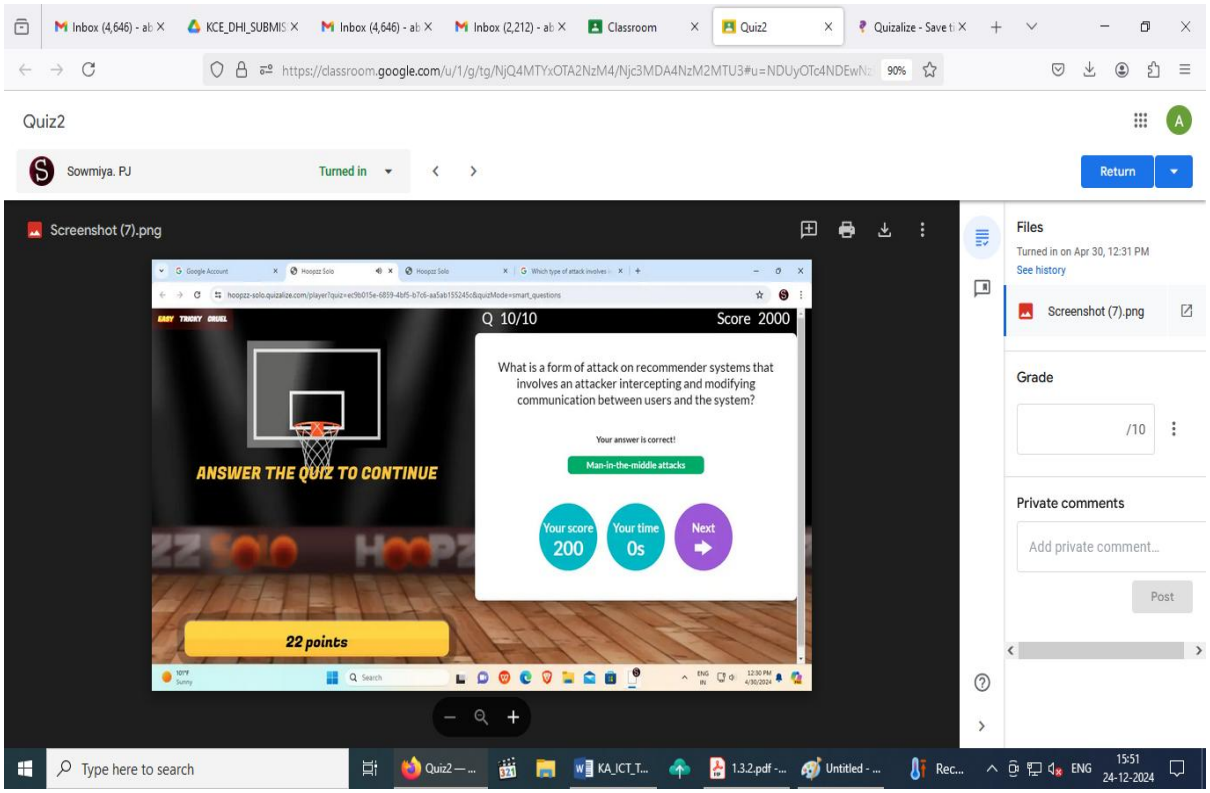
Quiz2
Sowmiya. PJ
Turned in
Return
Screenshot (7).png
Q 10/10
Score 2000
What is a form of attack on recommender systems that involves an attacker intercepting and modifying communication between users and the system?
Your answer is correct!
Man-in-the-middle attacks
Your score 200
Your time 0s
Next
ANSWER THE QUIZ TO CONTINUE
22 points
Files
Turned in on Apr 30, 12:31 PM
See history
Screenshot (7).png
Grade
/10
Private comments
Add private comment...
Post

Quizizz tool

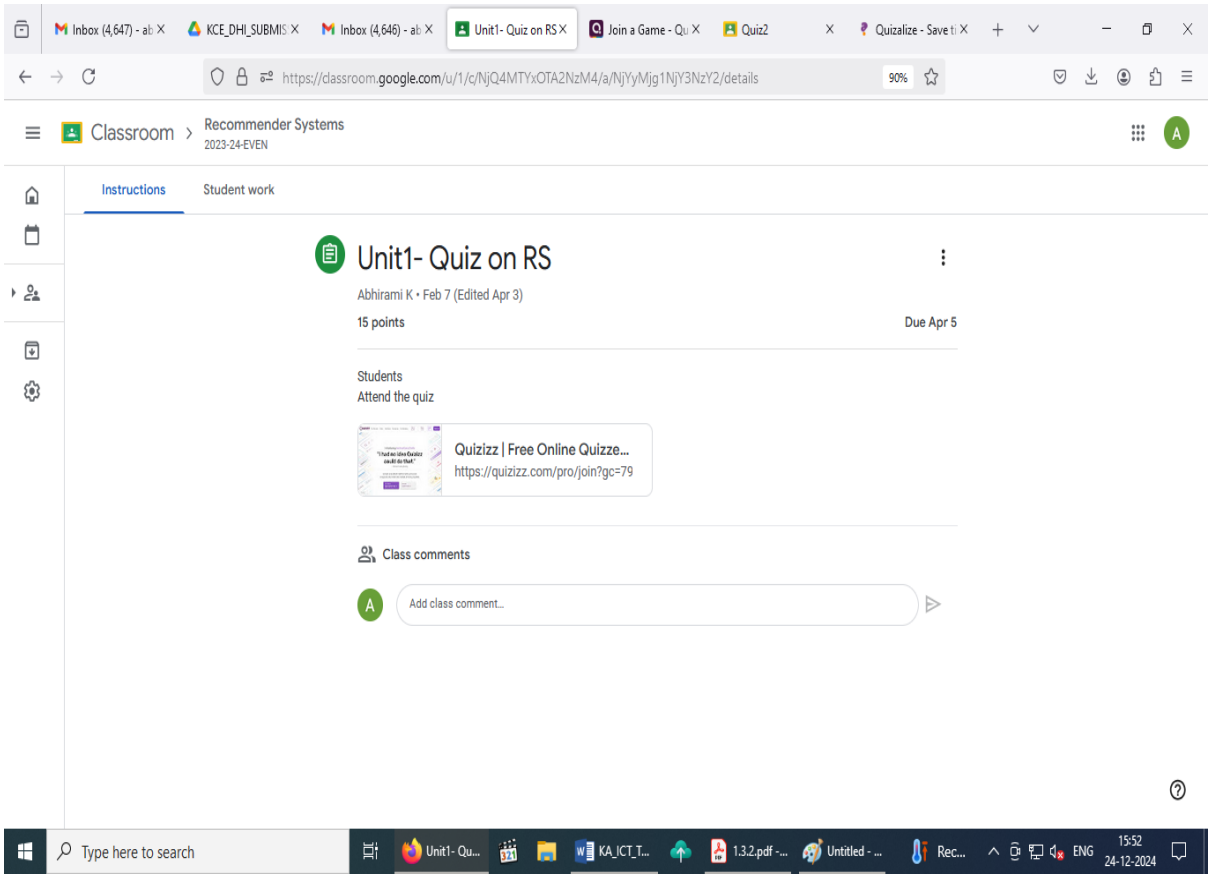

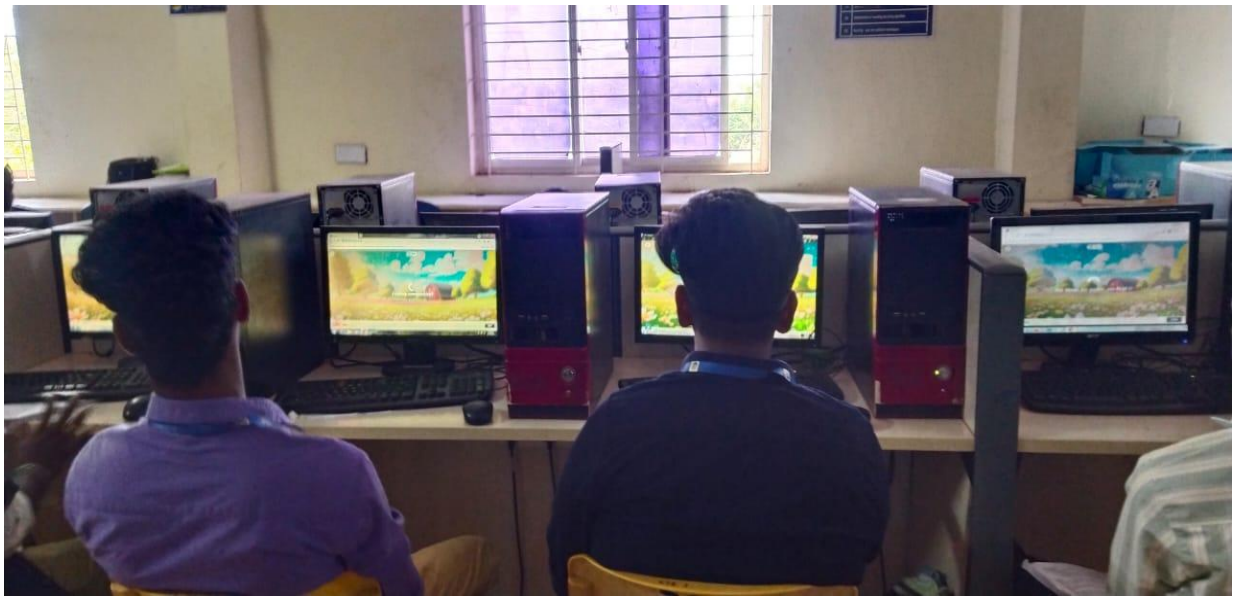

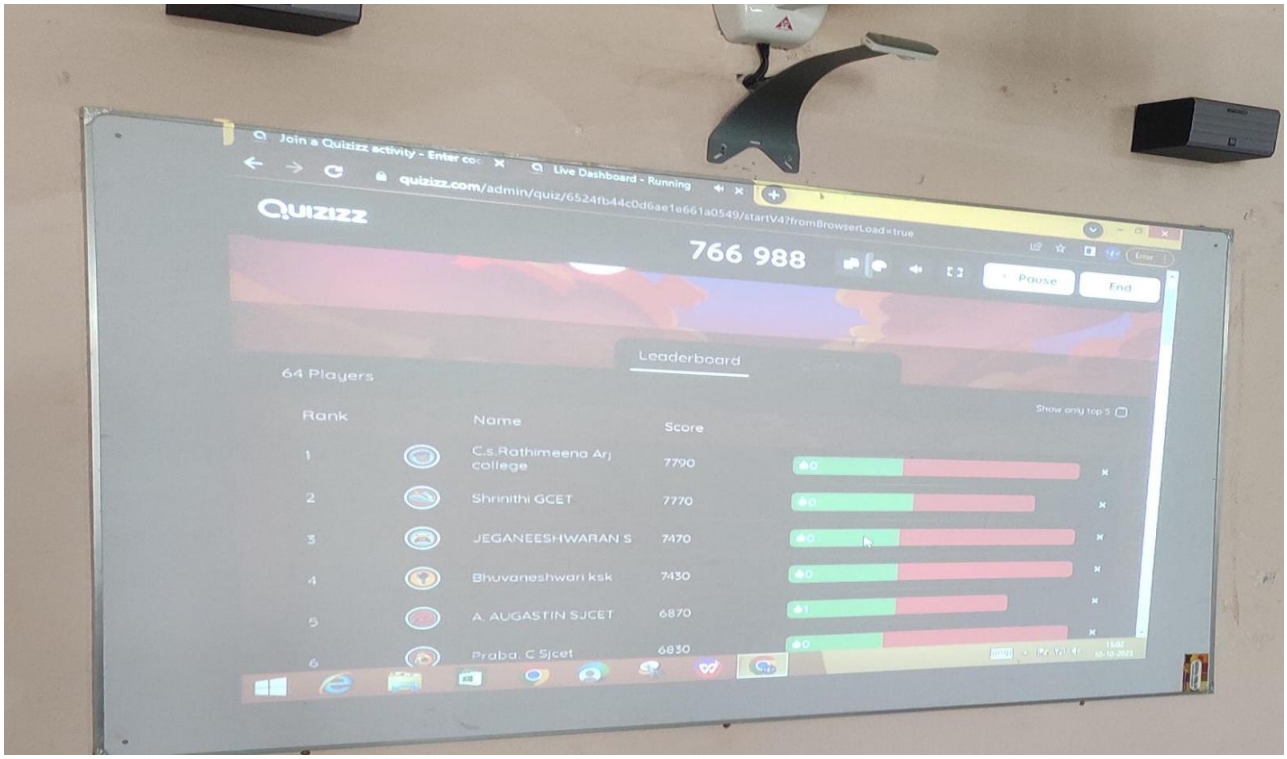
Join a Quizizz activity - Enter co
Live Dashboard - Running
quizizz.com/admin/quiz/6524fb44c0d6ae1e661a0549/startV4?fromBrowserLoad=true
Quizizz
766 988
Pause
End
Leaderboard
64 Players
Show only top 5
Rank
Name
Score
1 C.s.Rathimeena Arj college 7790
2 Shrinithi GCET 7770
3 JEGANEESHWARAN S 7470
4 Bhuvaneshwari ksk 7430
5 A. AUGASTIN SJCET 6870
6 Praba. C Sjcet 6830

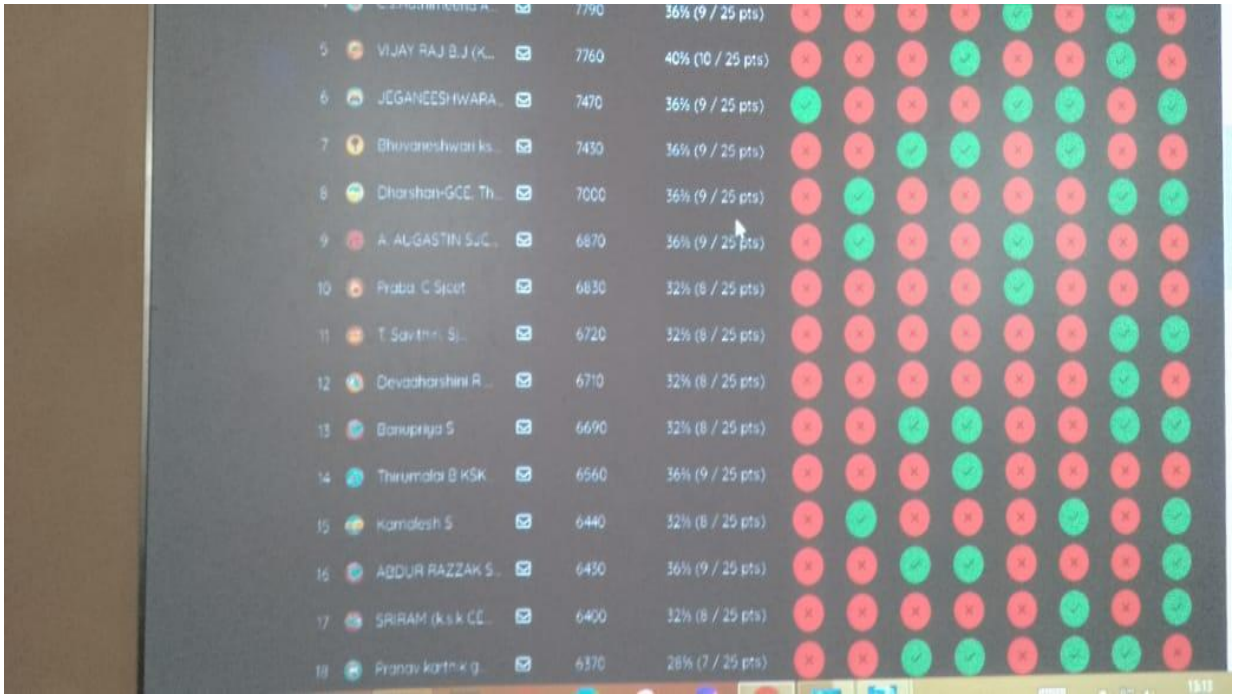
36% (9 / 25 pts)
5 VIJAY RAJ B.J (K... 7760 40% (10 / 25 pts)
6 JEGANEESHWARA... 7470 36% (9 / 25 pts)
7 Bhuvaneshwari ks... 7430 36% (9 / 25 pts)
8 Dharshini-GCE. Th... 7000 36% (9 / 25 pts)
9 A. AUGASTIN SJC... 6870 36% (9 / 25 pts)
10 Praba. C Sjcet 6830 32% (8 / 25 pts)
11 T. Savithri. Sj... 6720 32% (8 / 25 pts)
12 Devadharshini R... 6710 32% (8 / 25 pts)
13 Banupriya S 6690 32% (8 / 25 pts)
14 Thirumalai B KSK 6560 36% (9 / 25 pts)
15 Kamalesh S 6440 32% (8 / 25 pts)
16 ABDUR RAZZAK S... 6430 36% (9 / 25 pts)
17 SRIRAM (k.s.k CE... 6400 32% (8 / 25 pts)
18 Pranav karthik g... 6370 28% (7 / 25 pts)

DEPARTMENT OF ELECTRONICS AND COMMUNICATION ENGINEERING

ACADEMIC YEAR

2023-2024

KINGS COLLEGE OF ENGINEERING

Recognised under 2(f) & 12(B) of UGC
Approved by AICTE, New Delhi.
Affiliated to Anna University, Chennai.

ACCREDITED WITH GRADE B++ NAAC

ICT TOOLS

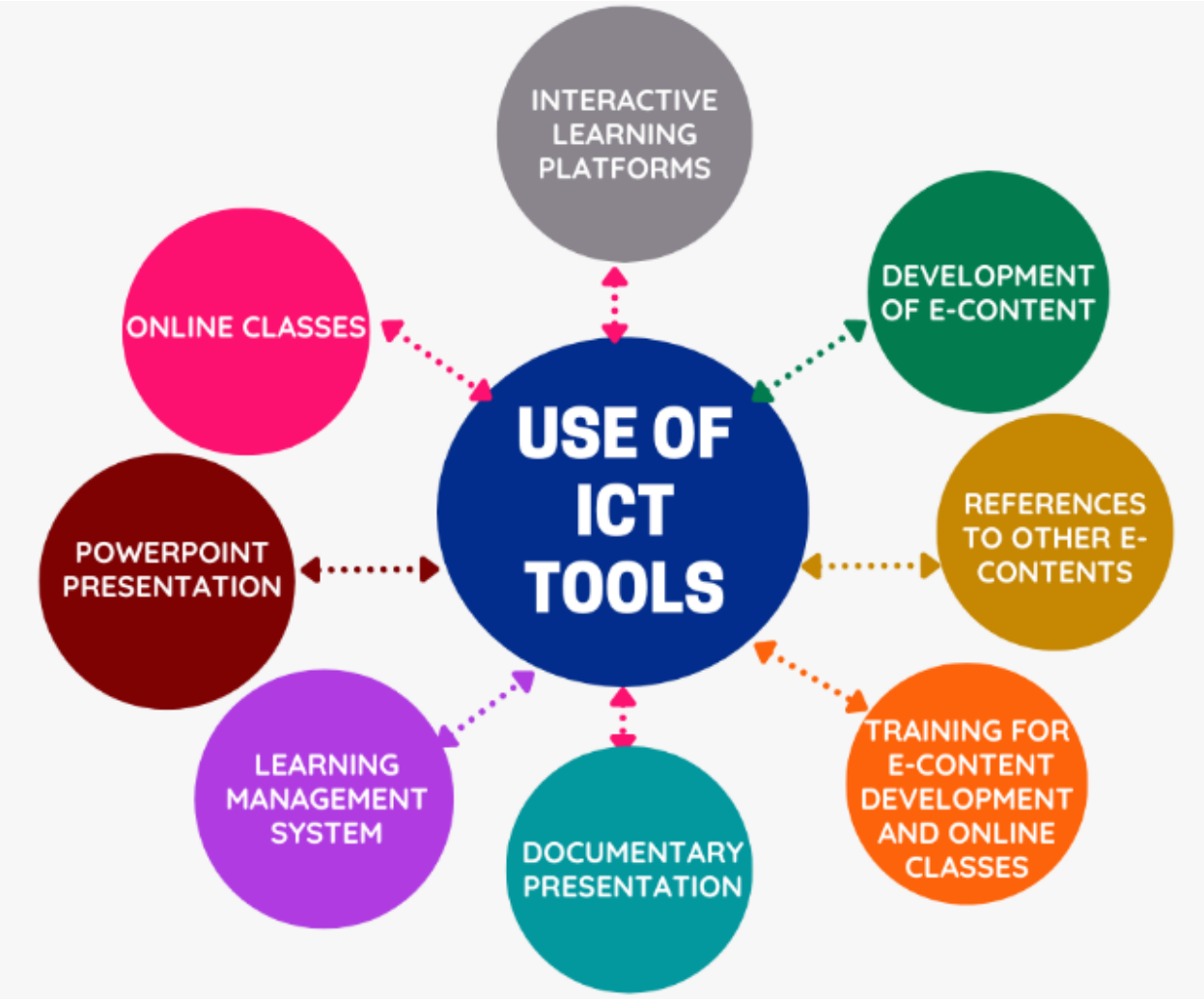

KINGS COLLEGE OF ENGINEERING

Recognised under 2(f) & 12(B) of UGC
Approved by AICTE, New Delhi.
Affiliated to Anna University, Chennai.

ACCREDITED WITH GRADE B++ NAAC

DEPARTMENT OF ELECTRONICS AND COMMUNICATION ENGINEERING

ACADEMIC YEAR 2023-2024

Subject: Transducer Engineering

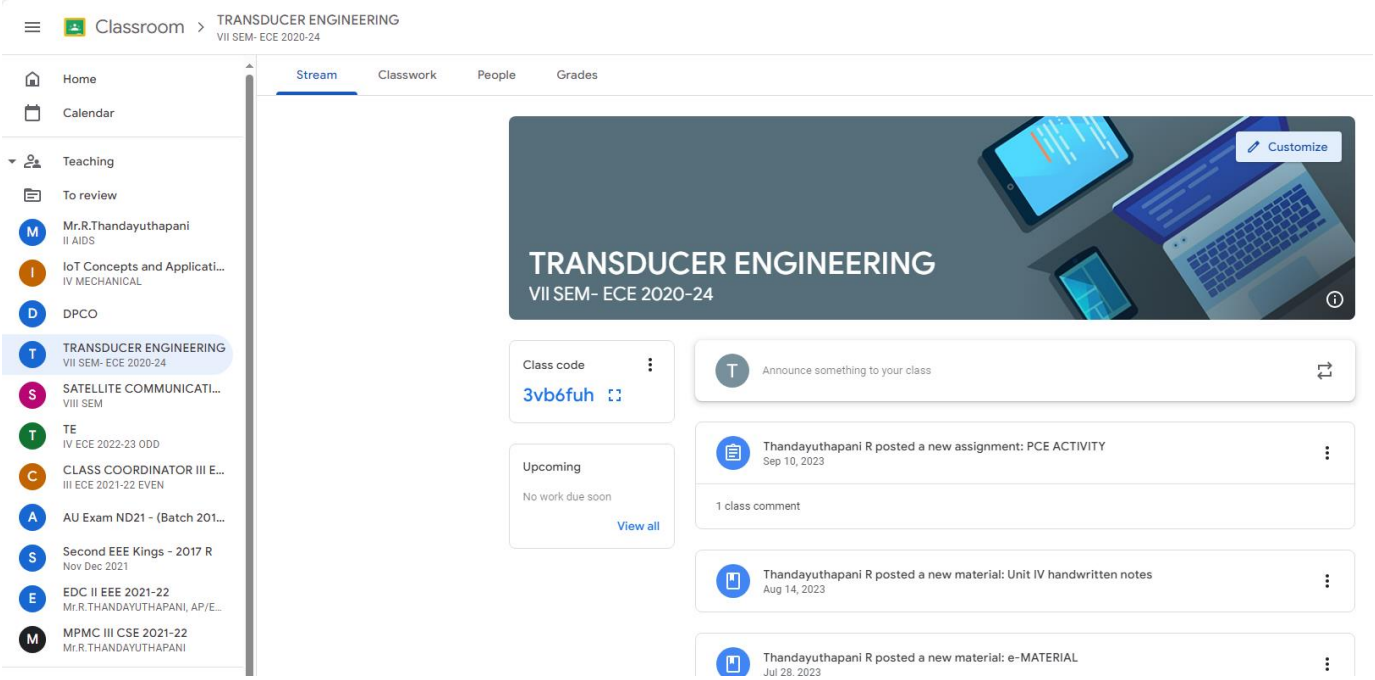

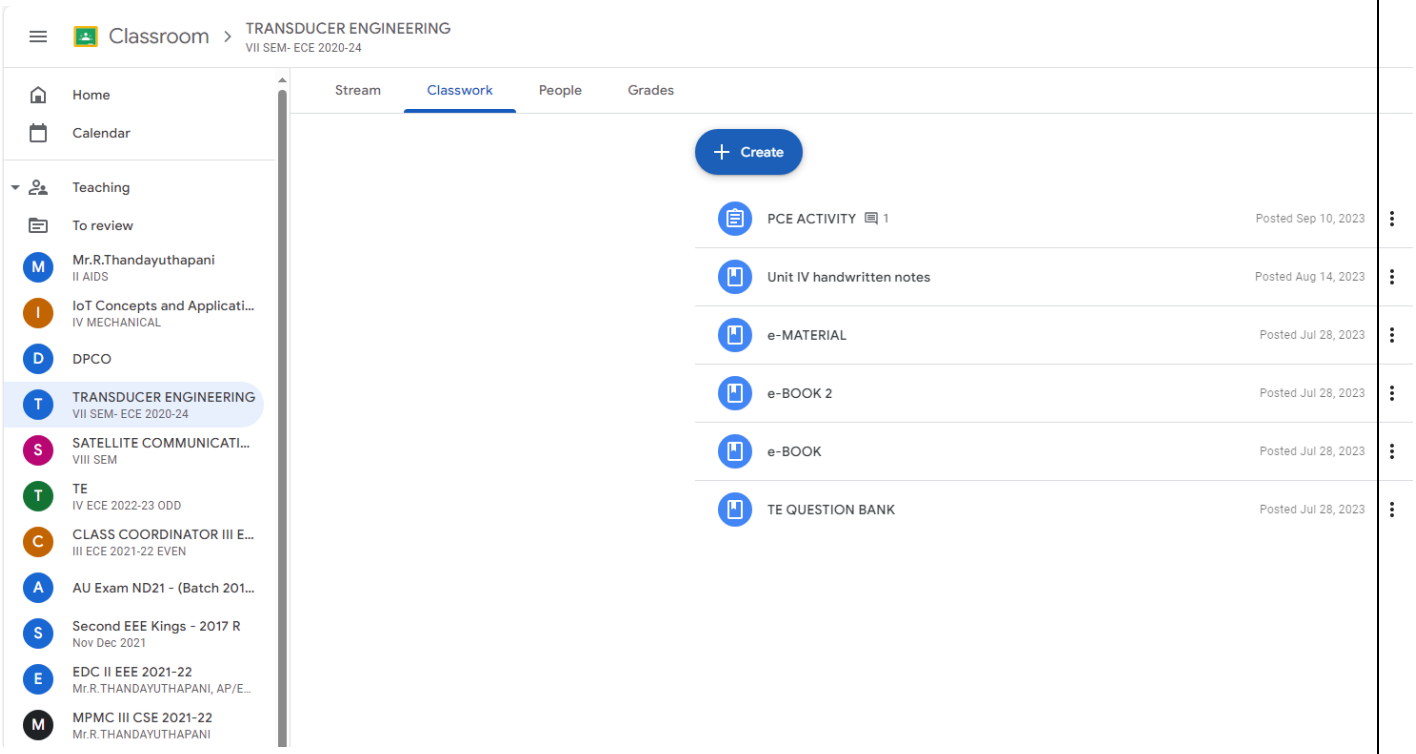

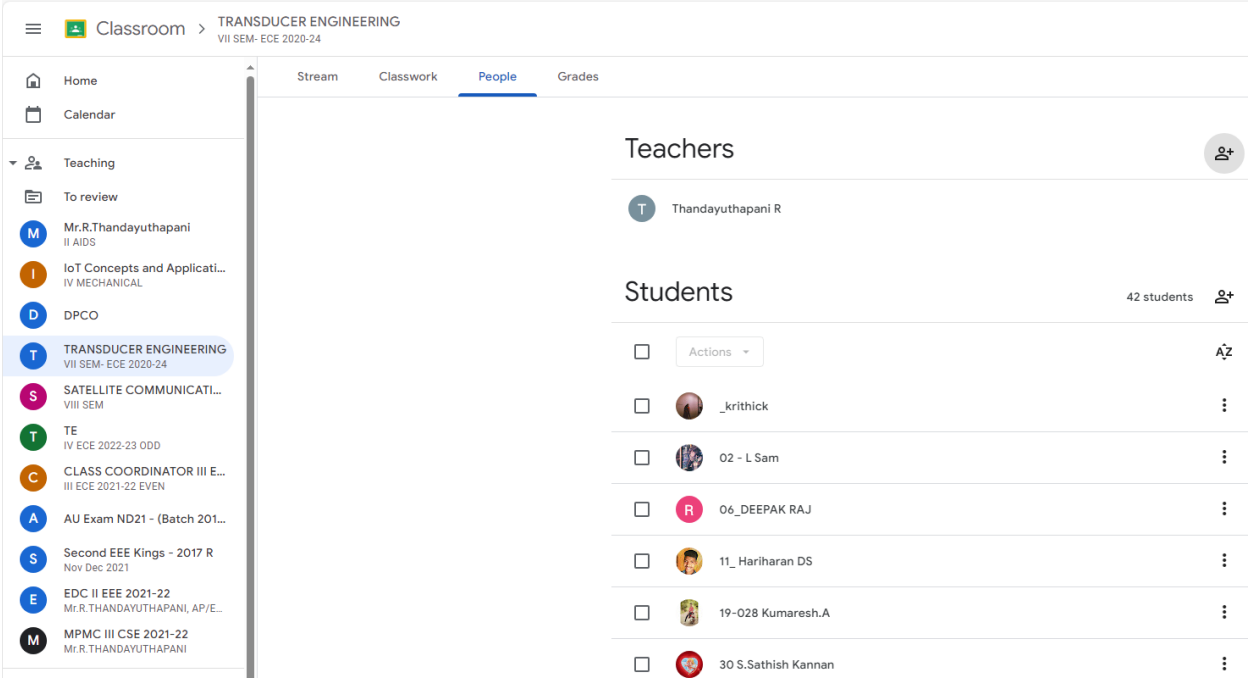

Subject: Digital Principles and Computer Organization

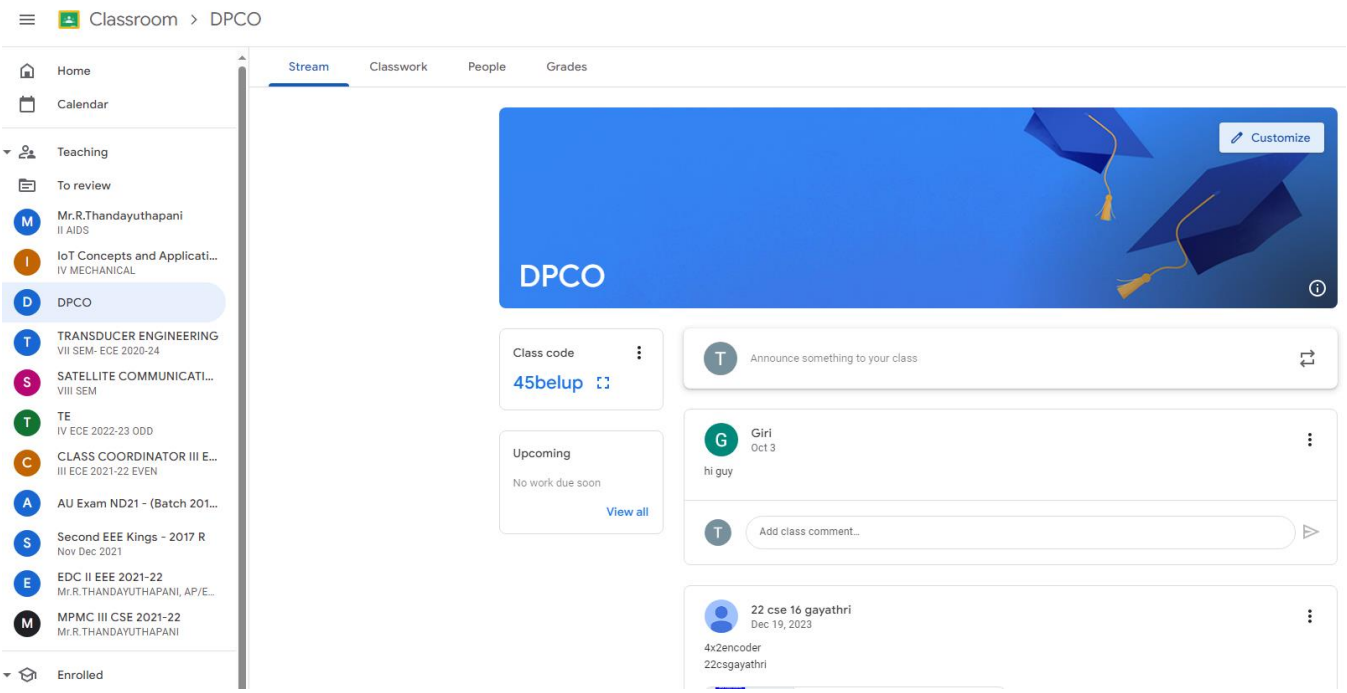

Classroom > DPCO

Home
Calendar
Teaching
To review
Mr.R.Thandayuthapani
II AIDS
IoT Concepts and Applicati...
IV MECHANICAL
DPCO
TRANSDUCER ENGINEERING
VII SEM- ECE 2020-24
SATELLITE COMMUNICATI...
VIII SEM
TE
IV ECE 2022-23 ODD
CLASS COORDINATOR III E...
III ECE 2021-22 EVEN
AU Exam ND21 - (Batch 201...
Second EEE Kings - 2017 R
Nov Dec 2021
EDC II EEE 2021-22
Mr.R.THANDAYUTHAPANI, AP/E...
MPMC III CSE 2021-22
Mr.R.THANDAYUTHAPANI

Stream | Classwork | People | Grades

+ Create

QB New	Posted Dec 12, 2023
E material 2	Posted Nov 23, 2023
DPCO LAB MANUAL	Posted Nov 20, 2023
QB	Posted Oct 8, 2023
E material	Posted Sep 28, 2023
Unit 2	Posted Sep 28, 2023
UNIT 1 DPCO	Posted Sep 28, 2023

Classroom > DPCO

Home
Calendar
Teaching
To review
Mr.R.Thandayuthapani
II AIDS
IoT Concepts and Applicati...
IV MECHANICAL
DPCO
TRANSDUCER ENGINEERING
VII SEM- ECE 2020-24
SATELLITE COMMUNICATI...
VIII SEM
TE
IV ECE 2022-23 ODD
CLASS COORDINATOR III E...
III ECE 2021-22 EVEN
AU Exam ND21 - (Batch 201...
Second EEE Kings - 2017 R
Nov Dec 2021
EDC II EEE 2021-22
Mr.R.THANDAYUTHAPANI, AP/E...
MPMC III CSE 2021-22
Mr.R.THANDAYUTHAPANI
Enrolled
To-do

Stream | Classwork | People | Grades

Teachers

Thandayuthapani R

Students

43 students

Actions

11_CSE Bhuvaneshwari B
22 cs 45 pradheesha
22 CSE 07 Archana .s
22 cse 13 R.Dhanyalakshmi
22 cse 14 Dharshini
22 cse 16 gayathri
22 CSE 17 Durga Devi N

KINGS COLLEGE OF ENGINEERING

Recognised under 2(f) & 12(B) of UGC
Approved by AICTE, New Delhi.
Affiliated to Anna University, Chennai.

ACCREDITED WITH GRADE B++ NAAC

DEPARTMENT OF ELECTRONICS AND COMMUNICATION ENGINEERING

ACADEMIC YEAR 2023-2024

Subject: Basic Electrical and Electronics Engineering

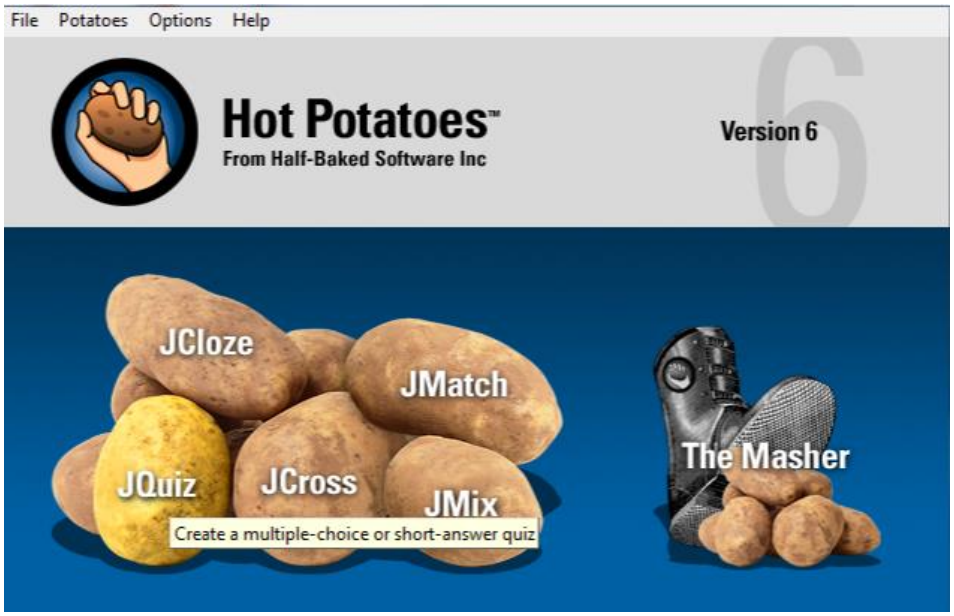

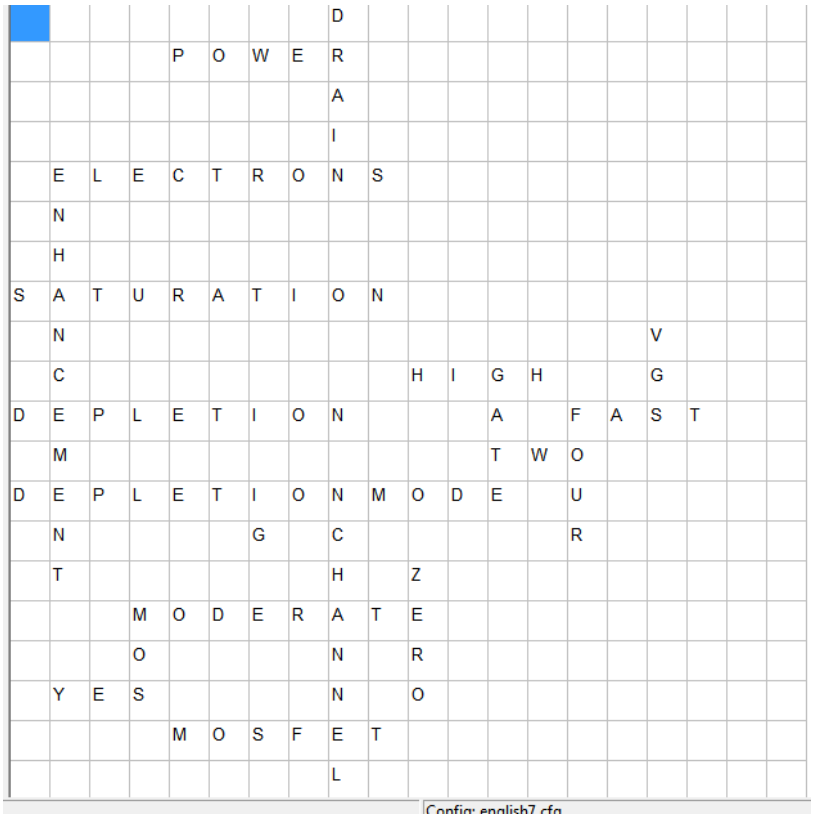

CROSSWORD PUZZLE ON MOSFET

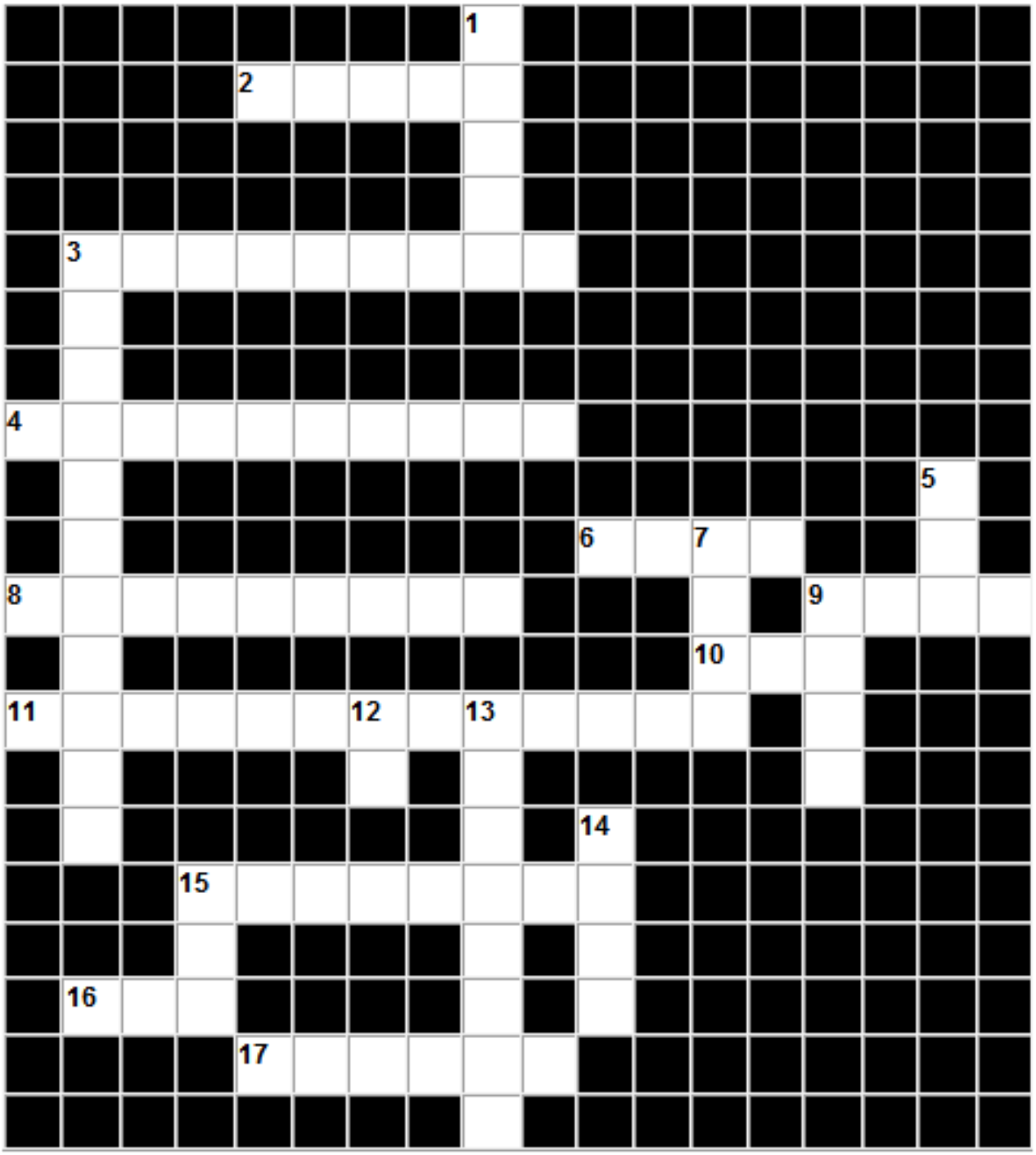

Across:

2 .....MOSFET is a device evolved from MOS integrated technology.

3 The arrow on the symbol of MOSFET indicates the direction of .....

4 The operating regions of MOSFET are Cut-Off Region, Ohmic Region and ..... Region.

6 MOSFET is designed to overcome ..... drain resistance.

8 The 2 modes of operation are enhancement mode and ..... mode

9 The switching speed of MOSFET is .....

10 How many modes of operation are there in MOSFET?

11 In which mode , channel is diffused between the source and drain.

15 MOSFET has..... input impedance

16 Can MOSFET be fabricated on a single chip?

17 The fastest switching device is .....

Down:

1 In the internal structure of a MOSFET, a parasitic BJT exists between the SOURCE AND .....TERMINALS.

3 In which mode , There is no channel in between Source and drain. ..... mode

5 The output characteristics of a MOSFET, is a plot of Id as a function of Vds with ..... as a parameter.

7 The 3 terminals of P-Type MOSFET are Drain, source and.....

9 How many terminals are there in MOSFET?

12 The controlling parameter in MOSFET is .....

13 Depletion mode is classified into P-channel and .....

14 MOSFET have .....Offset Voltage.

15 The MOSFET combines the areas of field effect..... technology.

PCE ACTIVITY- CROSS WORD PUZZLES ON BJT

Crossword

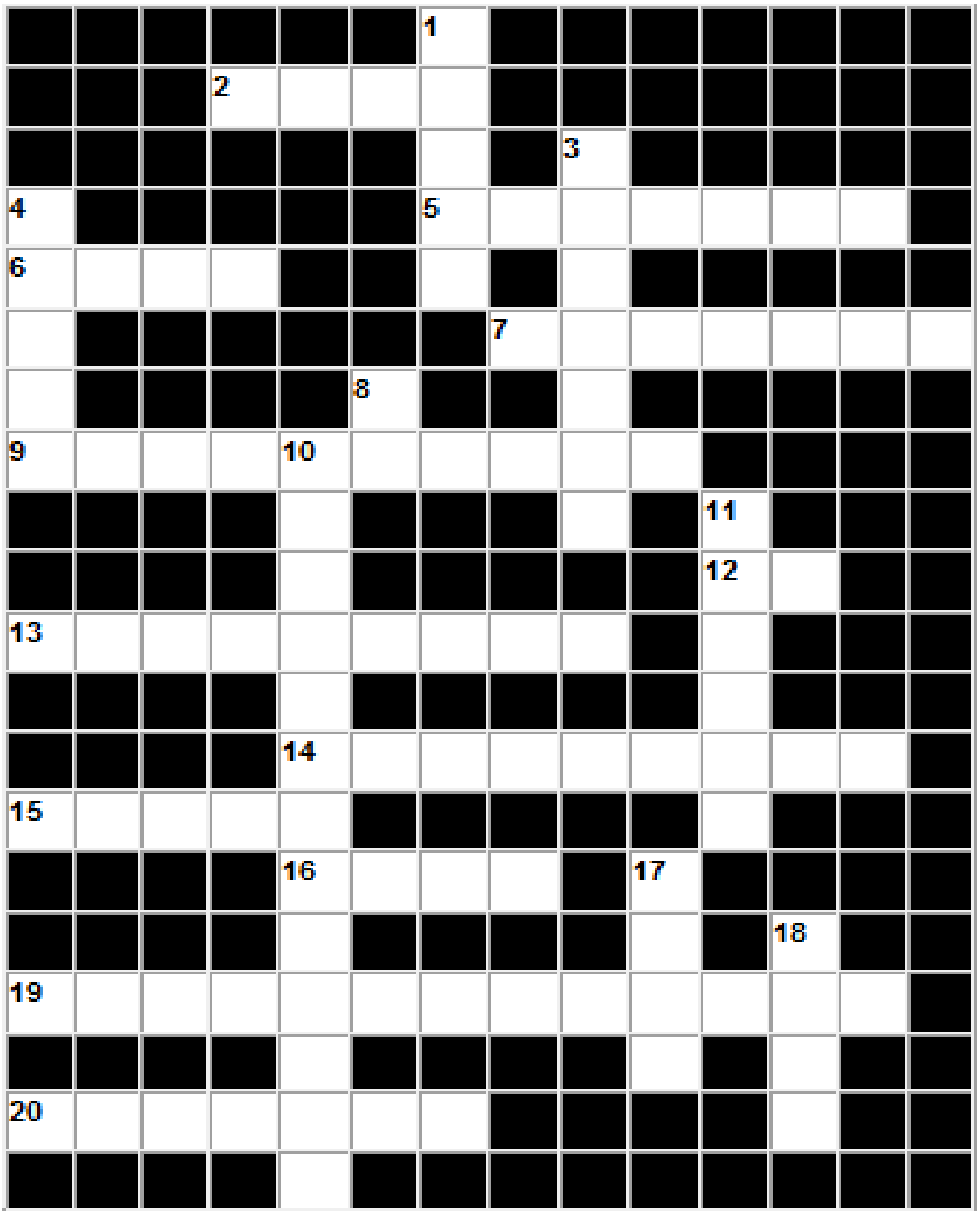

Across:

Down:

2 When there is no base current in a transistor switch, the output voltage from the transistor is .....

5 A circuit with a fixed emitter current is called ..... bias.

6 If the base resistor is ....., then the collector current will be zero.

7 The base of an NPN transistor is thin and ..... doped

9 If the base resistor is very small, the transistor will operate in the ..... region.

12 If the base supply voltage increases, the q point moves .....

13 Most of the electrons in the base of an NPN transistor flow into the.....

14 Who invented the first junction transistor?

15 A transistor acts like a ..... and a current source.

16 The current gain of a transistor is defined as the ratio of the collector current to the .....current

19 The emitter diode is usually .....

20 BJT is a ..... controlled device

1 A transistor has how many doped regions

3 Which depletion layer has 0.7 V as barrier potential.

4 In an NPN transistor, the majority carriers in the base are .....

8 If the base current is 100 Ma and the current gain is 30, the collector current is .....

10 For normal operation of the transistor, the collector diode has to be .....

11 The base emitter voltage is usually less than the base ..... voltage

17 The transistor will Amplify ..... signals

18 If the base resistor is open, what is the collector current?

PCE ACTIVITY - CROSS WORD PUZZLES ON DIODES

Crossword

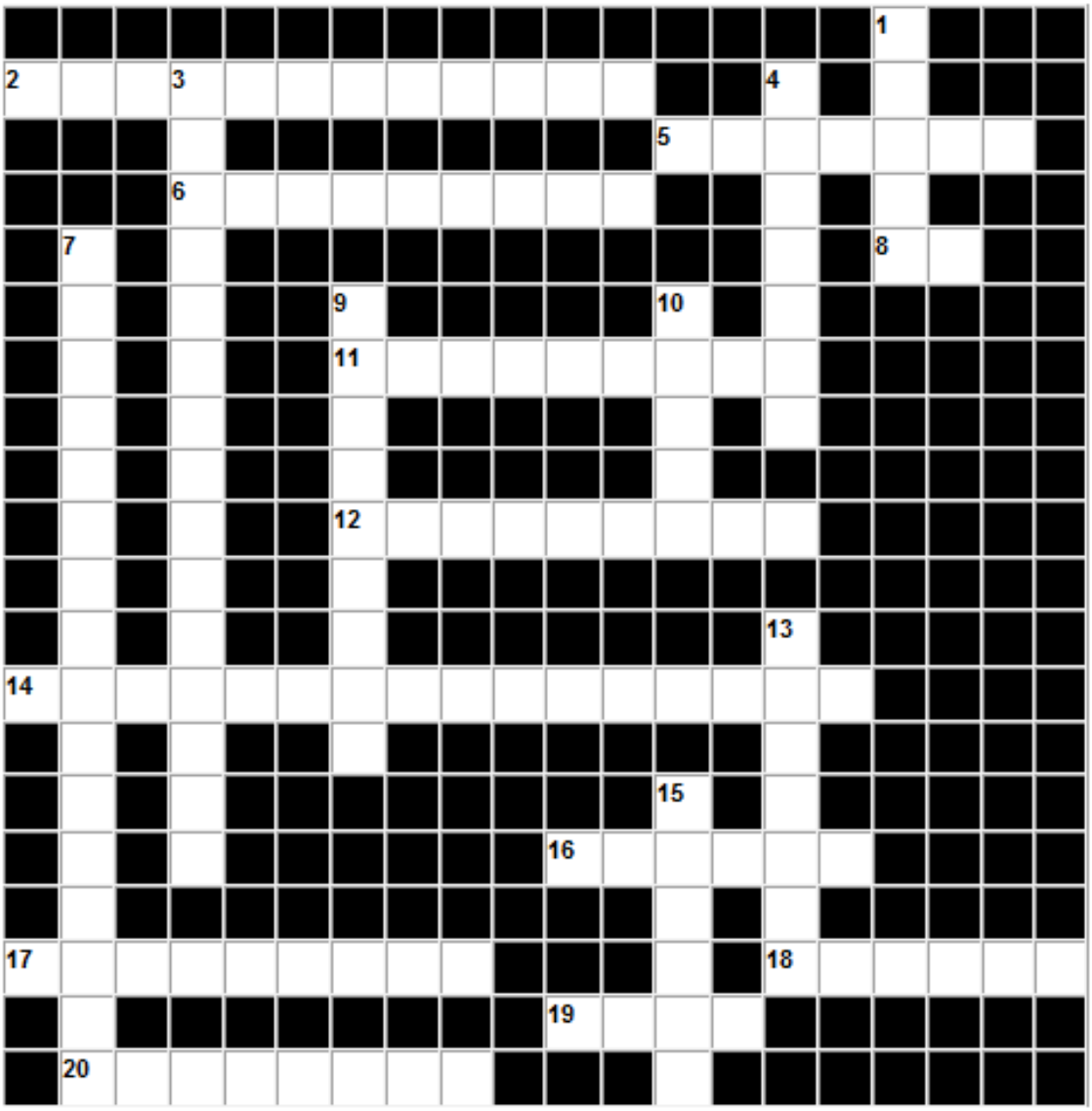

Across:

2 A 10 V power supply would use .....capacitor as filter capacitor.

5 For the same secondary voltage, the output voltage from a centre-tap rectifier is ..... than that of bridge rectifier

6 A crystal diode is a ..... device

Down:

1 A zener diode has .....breakdown voltage

3 In the breakdown region, a zener didoe behaves like a .....source.

4 A zener diode is always .....connected.

8 A crystal diode has one ..... junction

11 In N type semiconductor the majority charge carriers are .....

12 If the temperature of a crystal diode increases, then leakage current .....

14 A zener diode is used as a.....

16 When the graph between current through and voltage across a device is a straight line, the device is referred to as .....

17 When a crystal diode is used as a rectifier, the most important consideration is .....

18 The process of adding impurity to the intrinsic semiconductor is called--.....

19 If the a.c. input to a half-wave rectifier is an r.m.s value of 400/√2 volts, then diode PIV rating is .....

20 The d.c. resistance of a crystal diode is .....its a.c. resistance

7 The knee voltage of a crystal diode is approximately equal to .....

9 A crystal diode is used as a.....

10 In p-type semiconductor, the majority charge carriers are.....

13 If the arrow of crystal diode symbol is positive w.r.t. bar, then diode is _____ biased.

15 Specification of pn junction diode is .....

PCE ACTIVITY - CROSS WORD PUZZLE ON ELECTRIC CIRCUITS.

Crossword

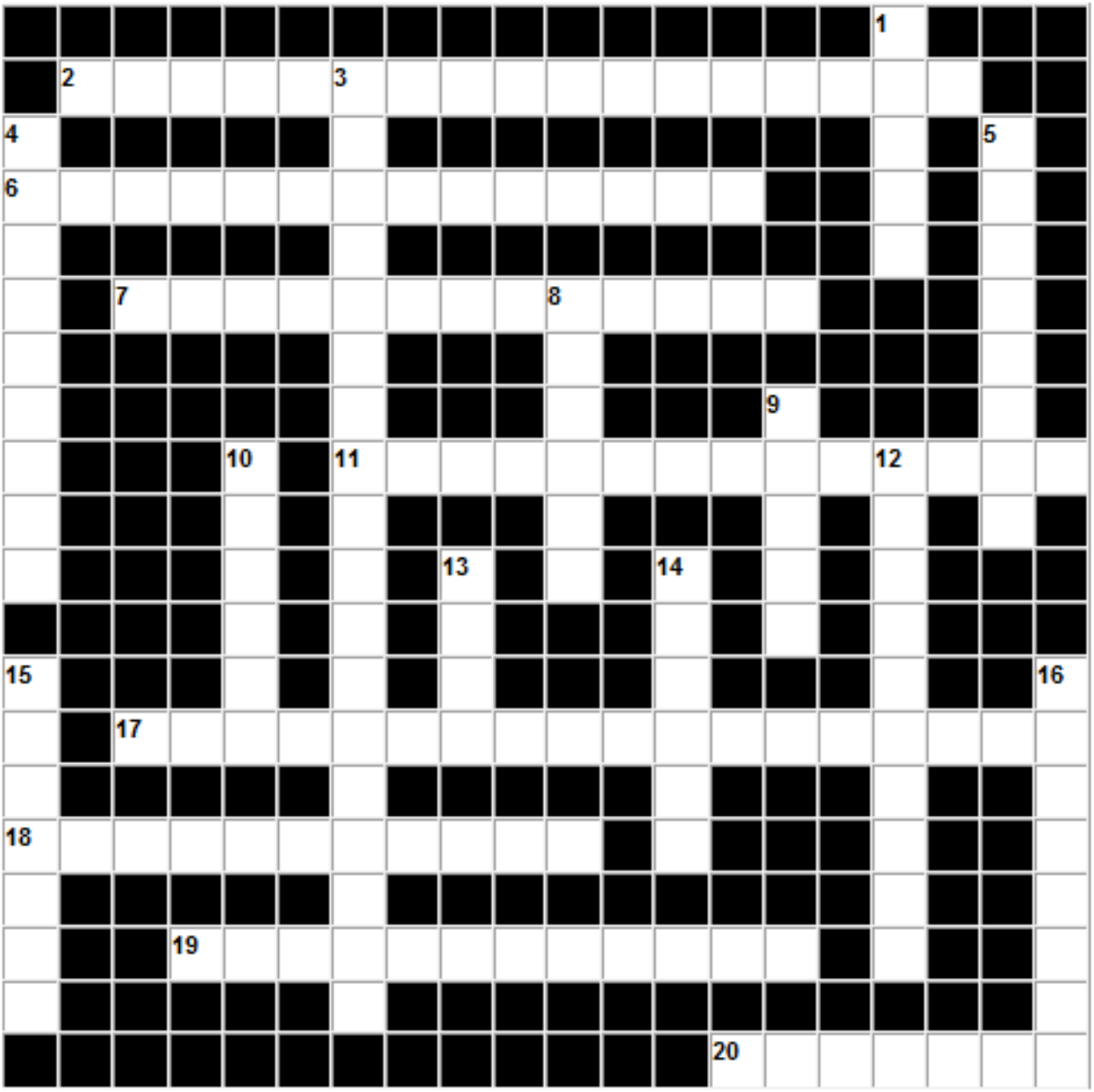

Across:

2 A supernode is situated between ....

6 The input applied to an Inverting amplifier is equal to -

7 The symbol Q refers to the

11 Mesh analysis is suitable for ..... .

17 A voltage equal to thevenin's voltage is

18 Network is designed with ..... to obtain high efficiency.

19 The basic laws for analyzing an electric circuit.

20 An instrument used to measure electric current .

Down:

1 There are 13 branches in a complicated network and nearly 8 nodes. ..... equations are required to solve the circuit in node-voltage method?

3 The other name of relative permittivity is

4 Source transformation is

5 A tank circuit is a ..... LC circuit

8 The S.I. Unit of Electric Current is------

9 20. The rate at which workdone by electrical energy per unit time is called the .....

10 symbol used for representing the Independent sources

12 The opposing capacity of materials, against the current flow.

13 How many types are the dependent sources?

14 A component that is used to close or break a circuit is--------

15 The specific resistance of a pure germanium

16 A component which provides resistance is called

DEPARTMENT OF ELECTRICAL & ELECTRONICS ENGINEERING

ACADEMIC YEAR

2023-2024

ICT TOOLS FOR EFFECTIVE TEACHING LEARNING PROCESS

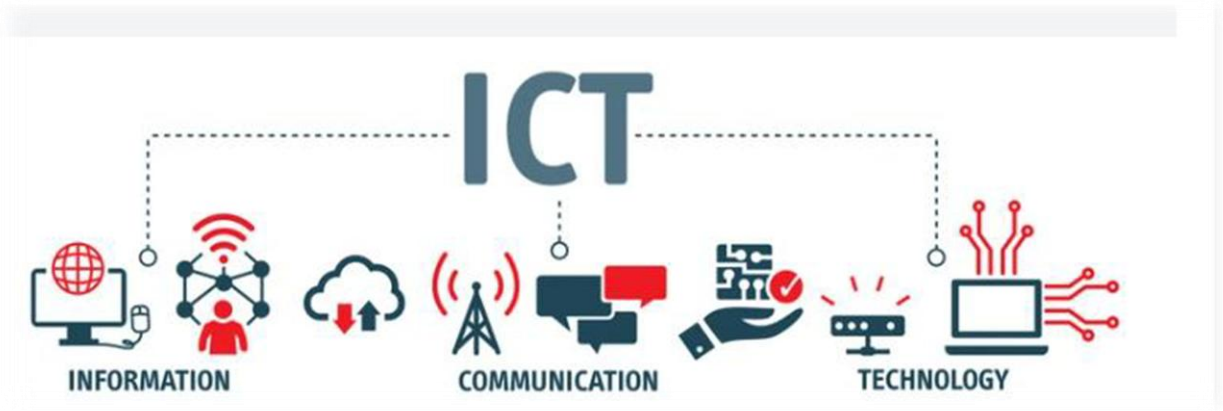

GOOGLE MEET:

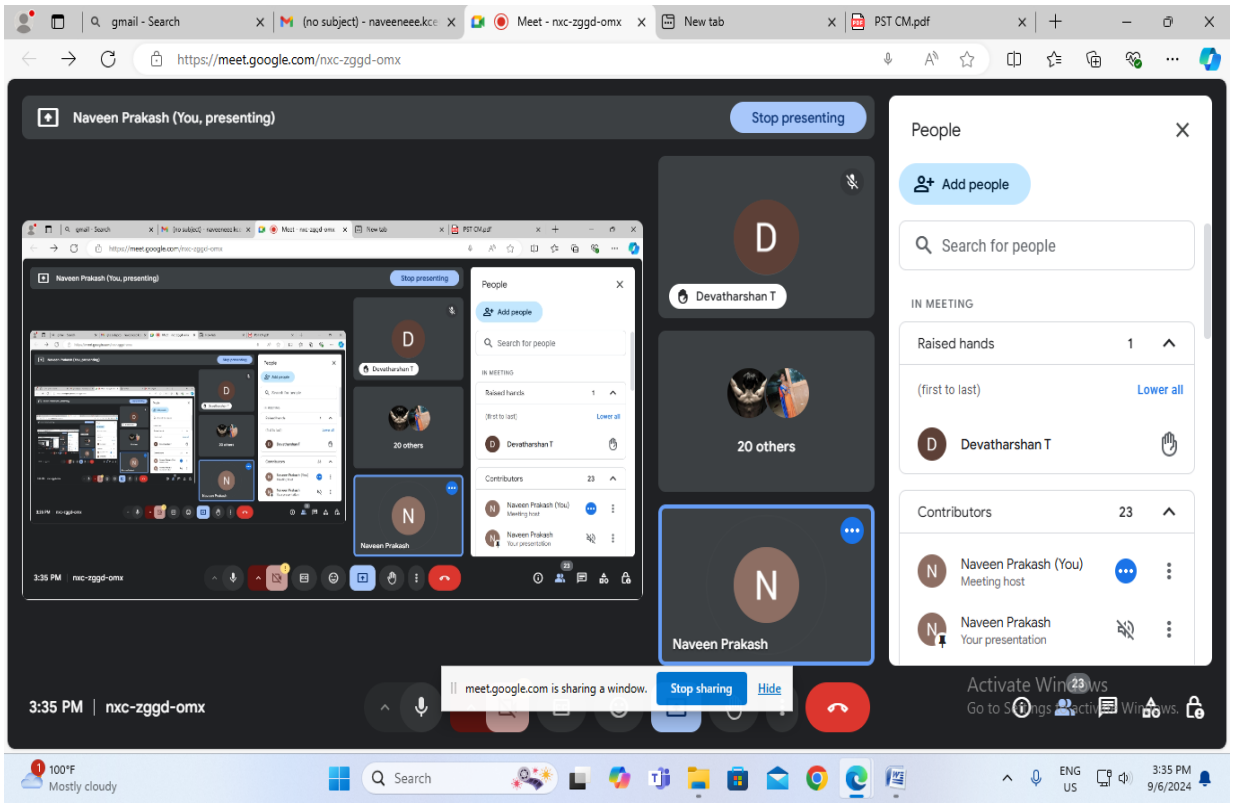
gmail - Search
(no subject) - naveeneee.kce
Meet - nxc-zggd-omx
New tab
PST CM.pdf
https://meet.google.com/nxc-zggd-omx
Naveen Prakash (You, presenting)
Stop presenting
People
Add people
Search for people
IN MEETING
Raised hands 1
(first to last)
Lower all
Devatharshan T
Contributors 23
Naveen Prakash (You)
Meeting host
Naveen Prakash
Your presentation
20 others
meet.google.com is sharing a window.
Stop sharing
Hide
3:35 PM | nxc-zggd-omx
100°F
Mostly cloudy
Search
ENG
US
3:35 PM
9/6/2024

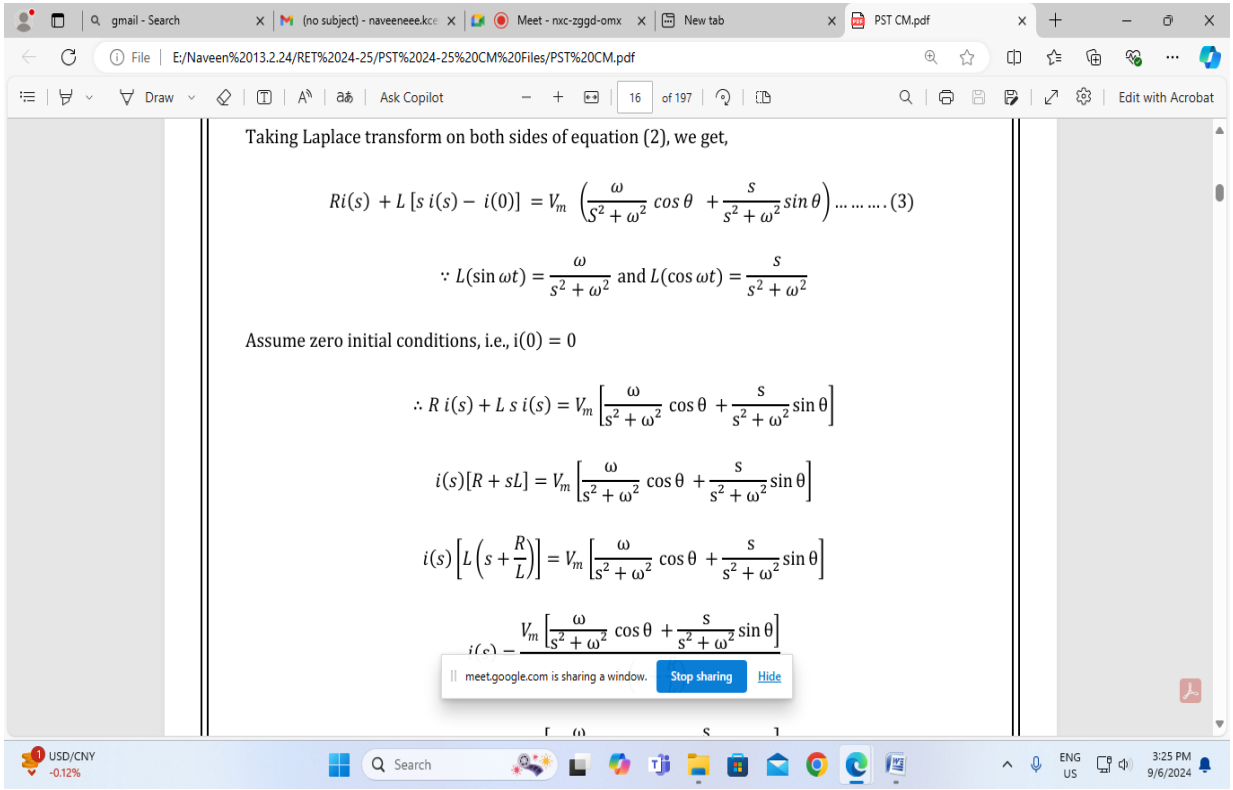
gmail - Search
(no subject) - naveeneee.kce
Meet - nxc-zggd-omx
New tab
PST CM.pdf
File
E:/Naveen%2013.2.24/RET%2024-25/PST%2024-25%20CM%20Files/PST%20CM.pdf
Draw
Ask Copilot
16 of 197
Edit with Acrobat
Taking Laplace transform on both sides of equation (2), we get,
$Ri(s) + L[s\,i(s) - i(0)] = V_m\left(\frac{\omega}{s^2+\omega^2}\cos\theta + \frac{s}{s^2+\omega^2}\sin\theta\right) \ldots\ldots\ldots(3)$
$\because L(\sin\omega t) = \frac{\omega}{s^2+\omega^2}$ and $L(\cos\omega t) = \frac{s}{s^2+\omega^2}$
Assume zero initial conditions, i.e., i(0) = 0
$\therefore R\,i(s) + L\,s\,i(s) = V_m\left[\frac{\omega}{s^2+\omega^2}\cos\theta + \frac{s}{s^2+\omega^2}\sin\theta\right]$
$i(s)[R + sL] = V_m\left[\frac{\omega}{s^2+\omega^2}\cos\theta + \frac{s}{s^2+\omega^2}\sin\theta\right]$
$i(s)\left[L\left(s+\frac{R}{L}\right)\right] = V_m\left[\frac{\omega}{s^2+\omega^2}\cos\theta + \frac{s}{s^2+\omega^2}\sin\theta\right]$
$i(s) = \frac{V_m\left[\frac{\omega}{s^2+\omega^2}\cos\theta + \frac{s}{s^2+\omega^2}\sin\theta\right]}{}$
meet.google.com is sharing a window.
Stop sharing
Hide
USD/CNY
-0.12%
Search
ENG
US
3:25 PM
9/6/2024

GOOGLE CLASSROOM:

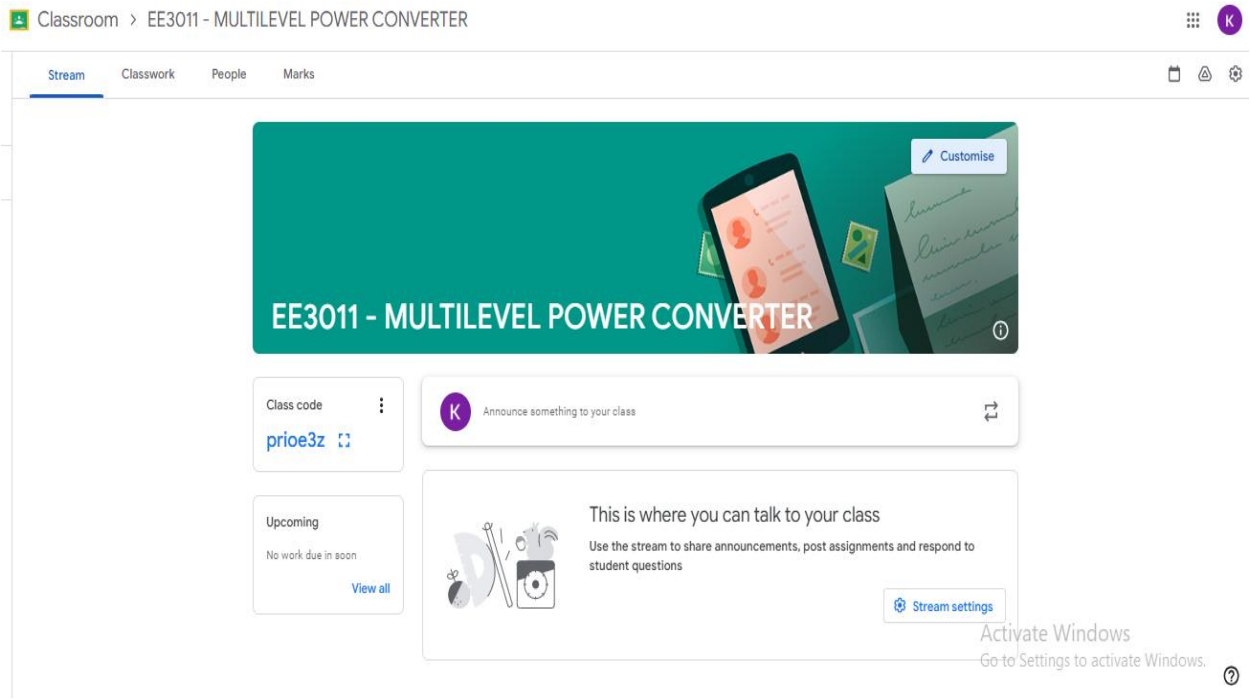

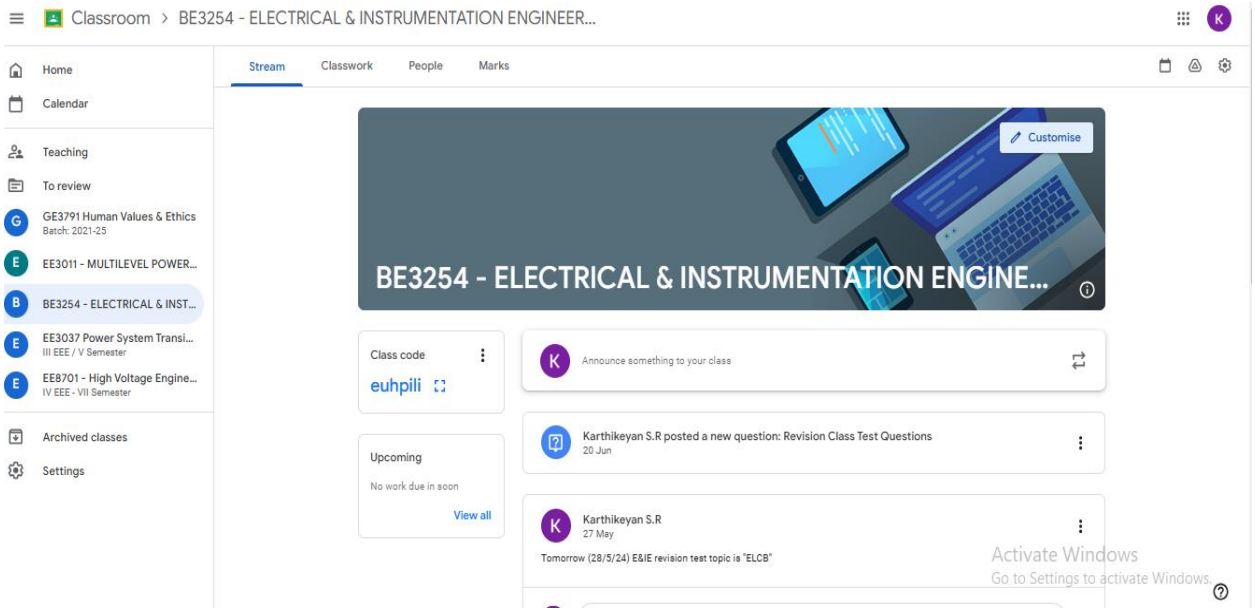

GOOGLE FORM:

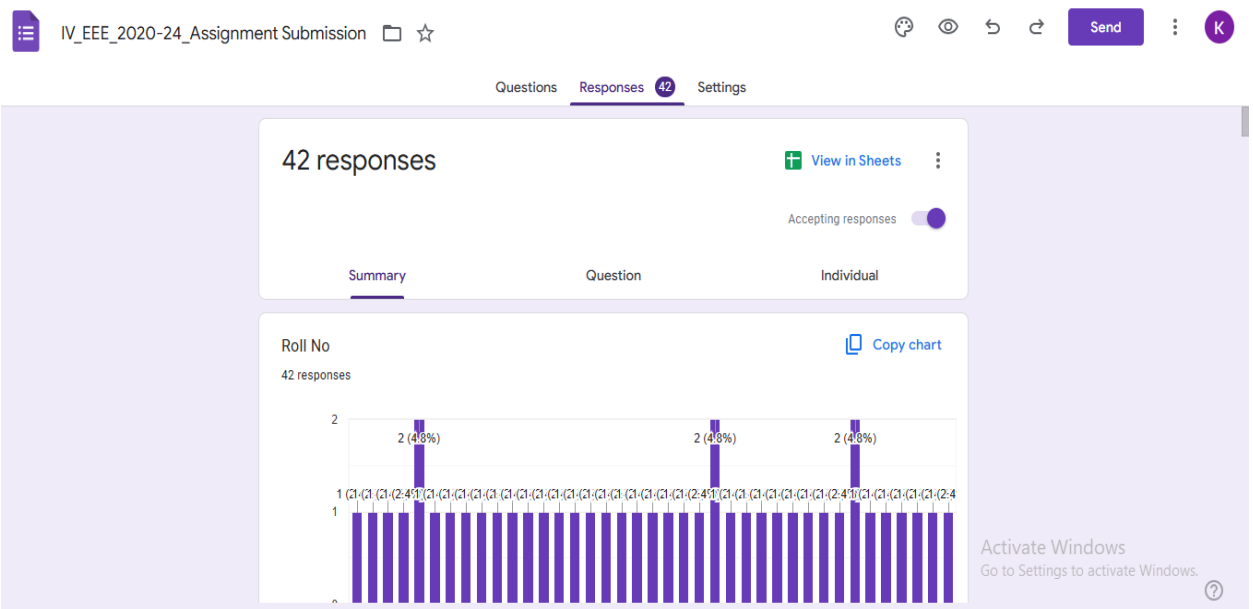
IV_EEE_2020-24_Assignment Submission
Send
K
Questions
Responses 42
Settings
42 responses
View in Sheets
Accepting responses
Summary
Question
Individual
Roll No
Copy chart
42 responses
2
1
2 (4.8%)
2 (4.8%)
2 (4.8%)
Activate Windows
Go to Settings to activate Windows.

KINGS COLLEGE OF ENGINEERING

Recognised under 2(f) & 12(B) of UGC
Approved by AICTE, New Delhi.
Affiliated to Anna University, Chennai.

ACCREDITED WITH GRADE B++ NAAC

Department of mechanical engineering

KINGS COLLEGE OF ENGINEERING

Recognised under 2(f) & 12(B) of UGC
Approved by AICTE, New Delhi.
Affiliated to Anna University, Chennai.

ACCREDITED WITH GRADE B++ NAAC

DEPARTMENT OF MECHANICAL ENGINEERING

ACADEMIC YEAR 2023-24

ICT TOOLS FOR EFFECTIVE TEACHING LEARNING PROCESS

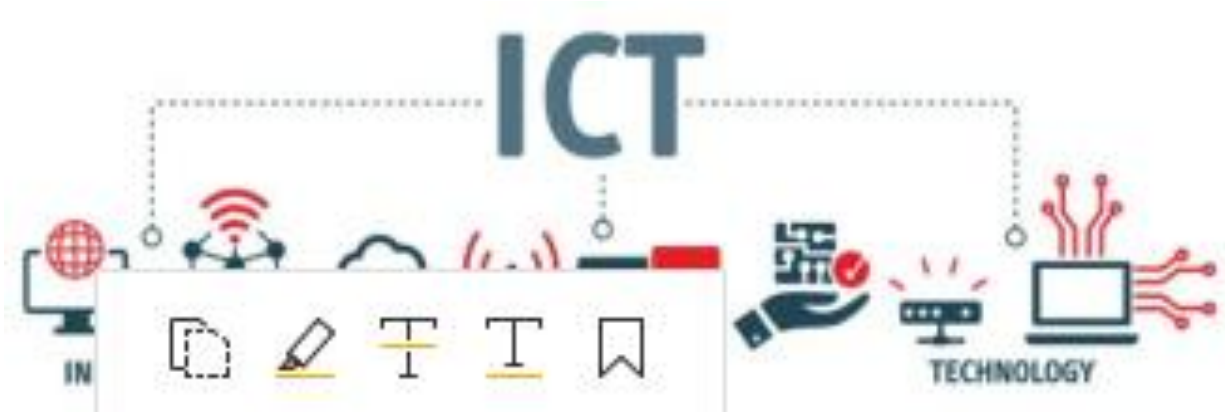

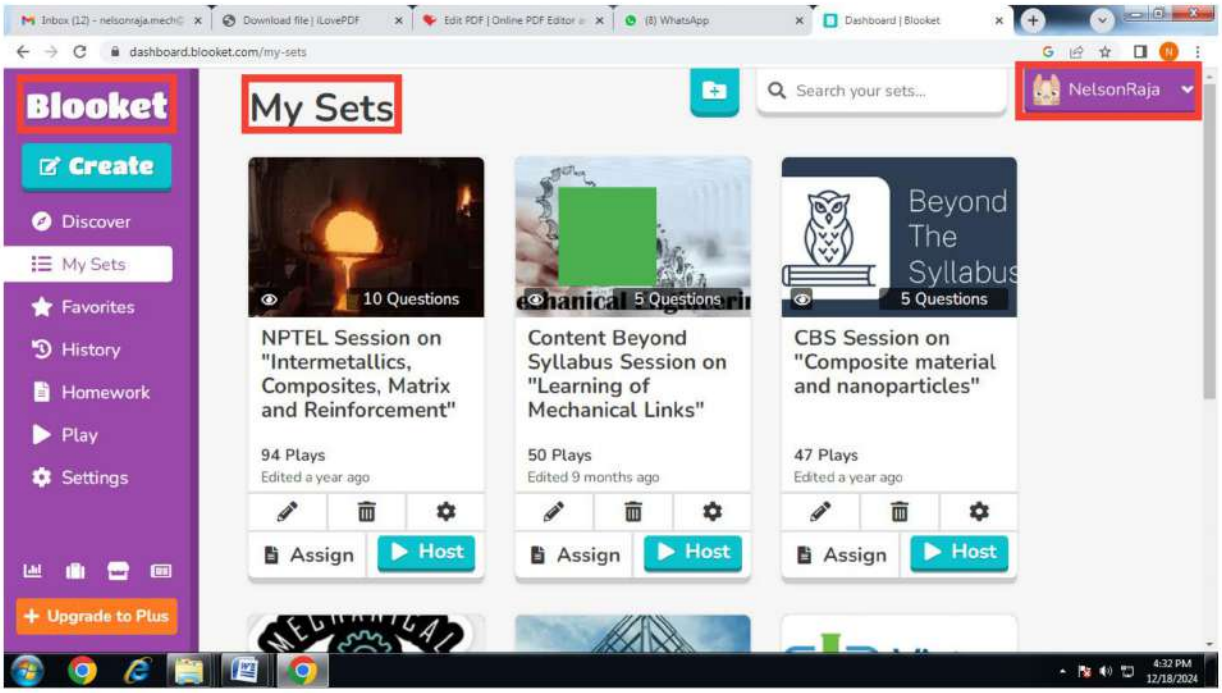
Inbox (12) - nelsonraja.mech
Download file | iLovePDF
Edit PDF | Online PDF Editor
(8) WhatsApp
Dashboard | Blooket
dashboard.blooket.com/my-sets
Blooket
Create
Discover
My Sets
Favorites
History
Homework
Play
Settings
Upgrade to Plus
My Sets
Search your sets...
NelsonRaja
10 Questions
NPTEL Session on "Intermetallics, Composites, Matrix and Reinforcement"
94 Plays
Edited a year ago
Assign
Host
5 Questions
Content Beyond Syllabus Session on "Learning of Mechanical Links"
50 Plays
Edited 9 months ago
Assign
Host
Beyond The Syllabus
5 Questions
CBS Session on "Composite material and nanoparticles"
47 Plays
Edited a year ago
Assign
Host
4:32 PM
12/18/2024

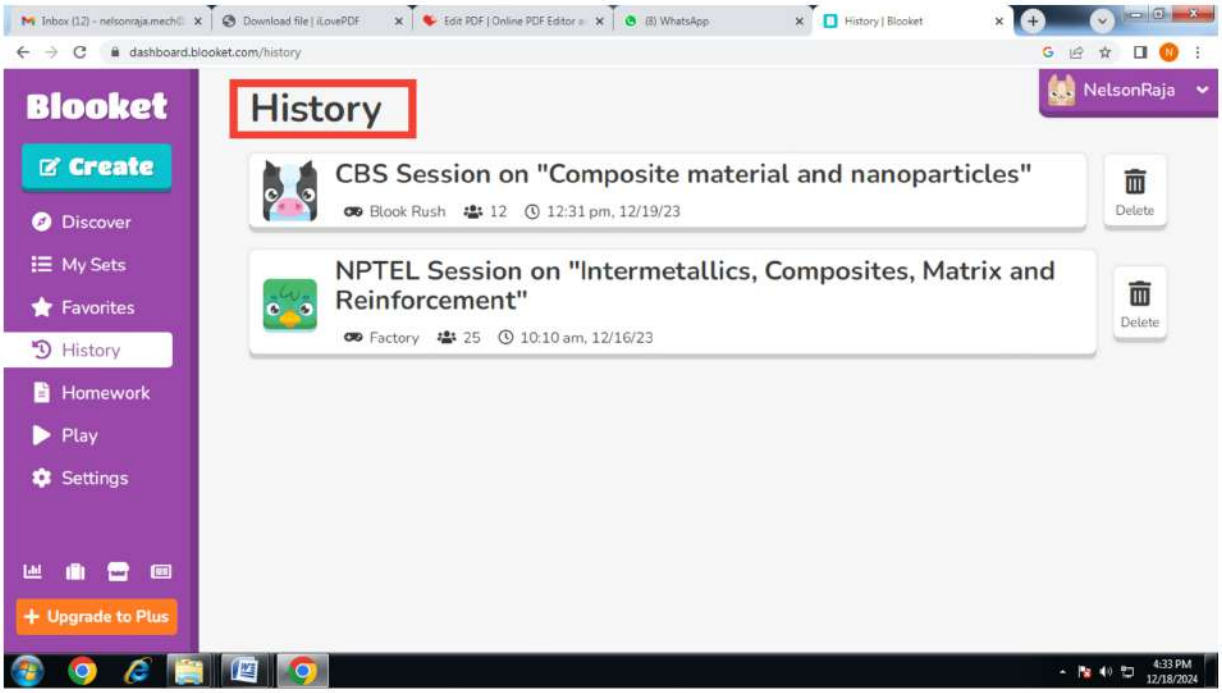
Inbox (12) - nelsonraja.mech
Download file | iLovePDF
Edit PDF | Online PDF Editor
(8) WhatsApp
History | Blooket
dashboard.blooket.com/history
Blooket
Create
Discover
My Sets
Favorites
History
Homework
Play
Settings
Upgrade to Plus

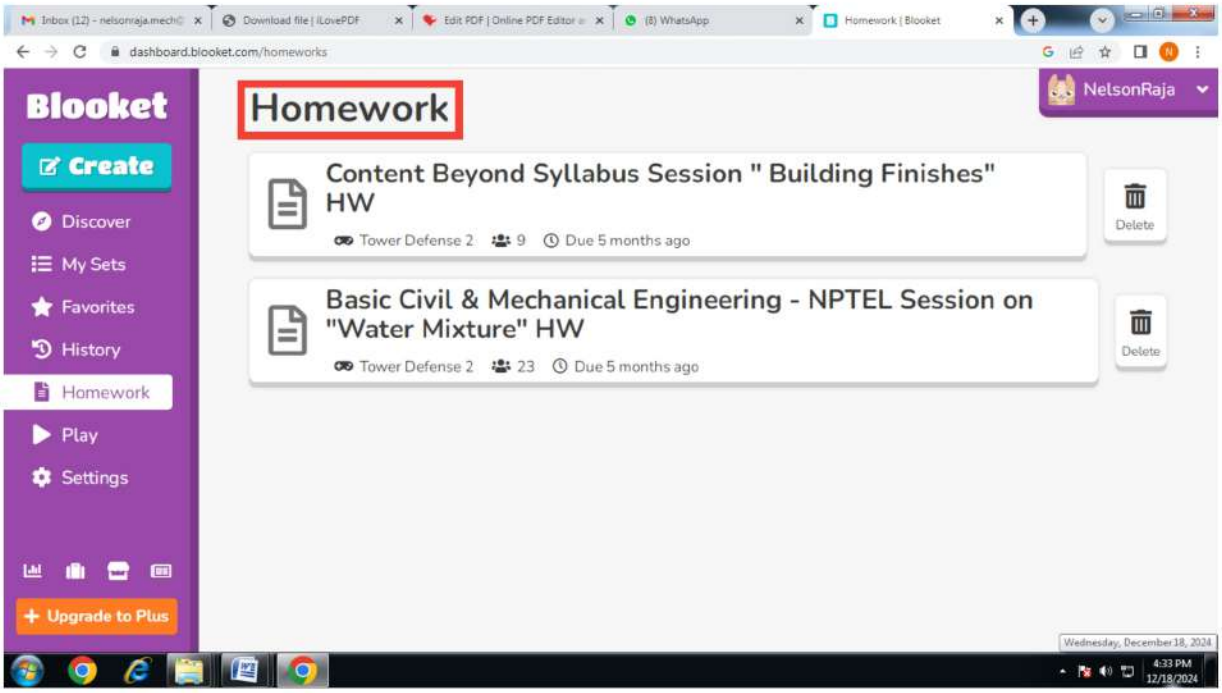

History
NelsonRaja
CBS Session on "Composite material and nanoparticles"
Blook Rush
12
12:31 pm, 12/19/23
Delete
NPTEL Session on "Intermetallics, Composites, Matrix and Reinforcement"
Factory
25
10:10 am, 12/16/23
Delete
4:33 PM
12/18/2024

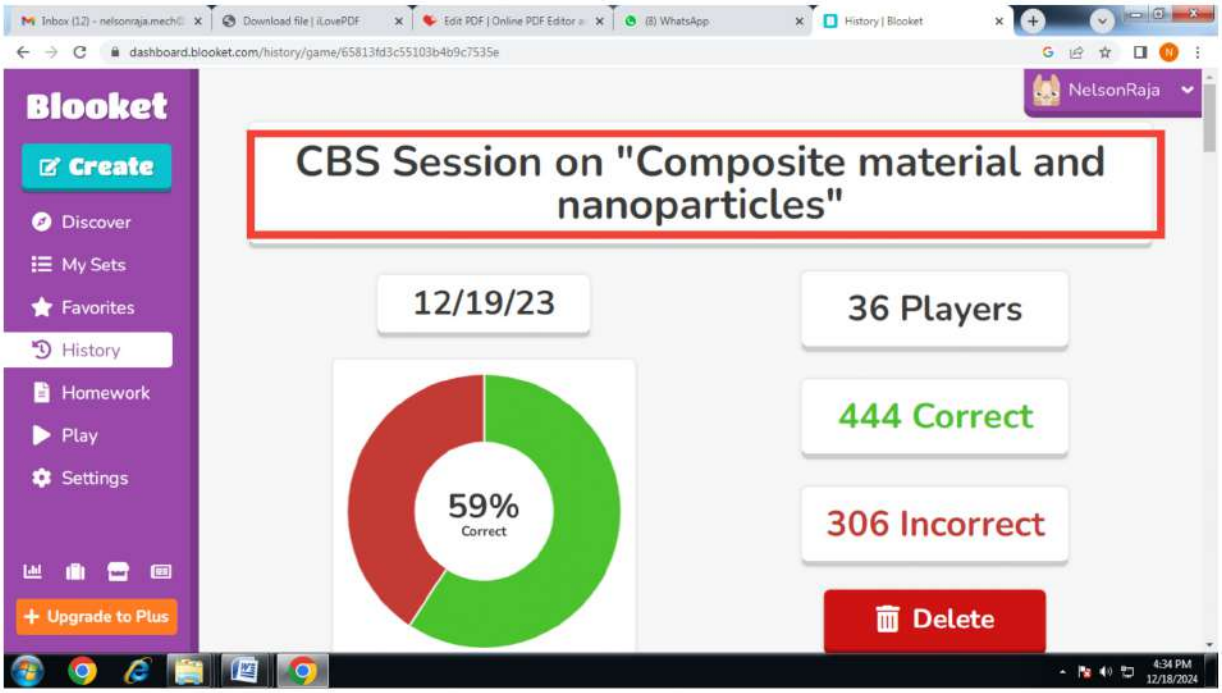

Homework | Blooket
dashboard.blooket.com/homeworks
Blooket
Create
Discover
My Sets
Favorites
History
Homework
Play
Settings
Upgrade to Plus
NelsonRaja
Homework
Content Beyond Syllabus Session " Building Finishes" HW
Tower Defense 2
9
Due 5 months ago
Delete
Basic Civil & Mechanical Engineering - NPTEL Session on "Water Mixture" HW
Tower Defense 2
23
Due 5 months ago
Delete
Wednesday, December 18, 2024
4:33 PM
12/18/2024

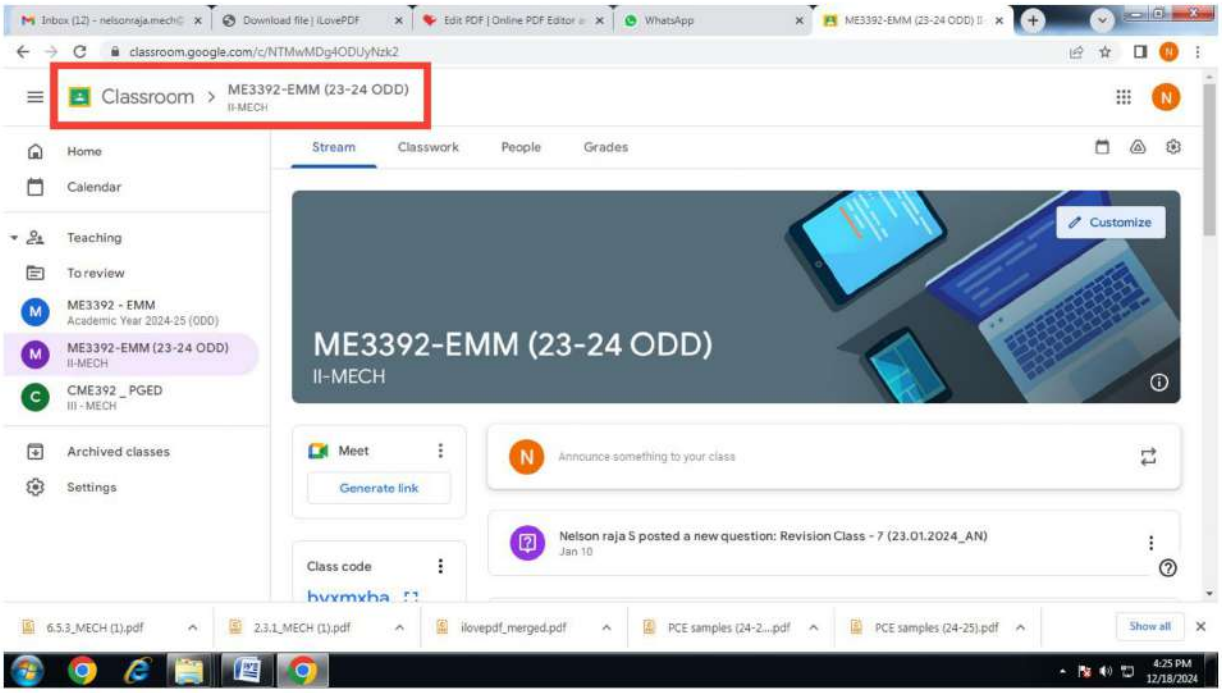

History | Blooket
dashboard.blooket.com/history/game/65813fd3c55103b4b9c753Se
Blooket
Create
Discover
My Sets
Favorites
History
Homework
Play
Settings
Upgrade to Plus
NelsonRaja
CBS Session on "Composite material and nanoparticles"
12/19/23
36 Players
444 Correct
306 Incorrect
59%
Correct
Delete
4:34 PM
12/18/2024

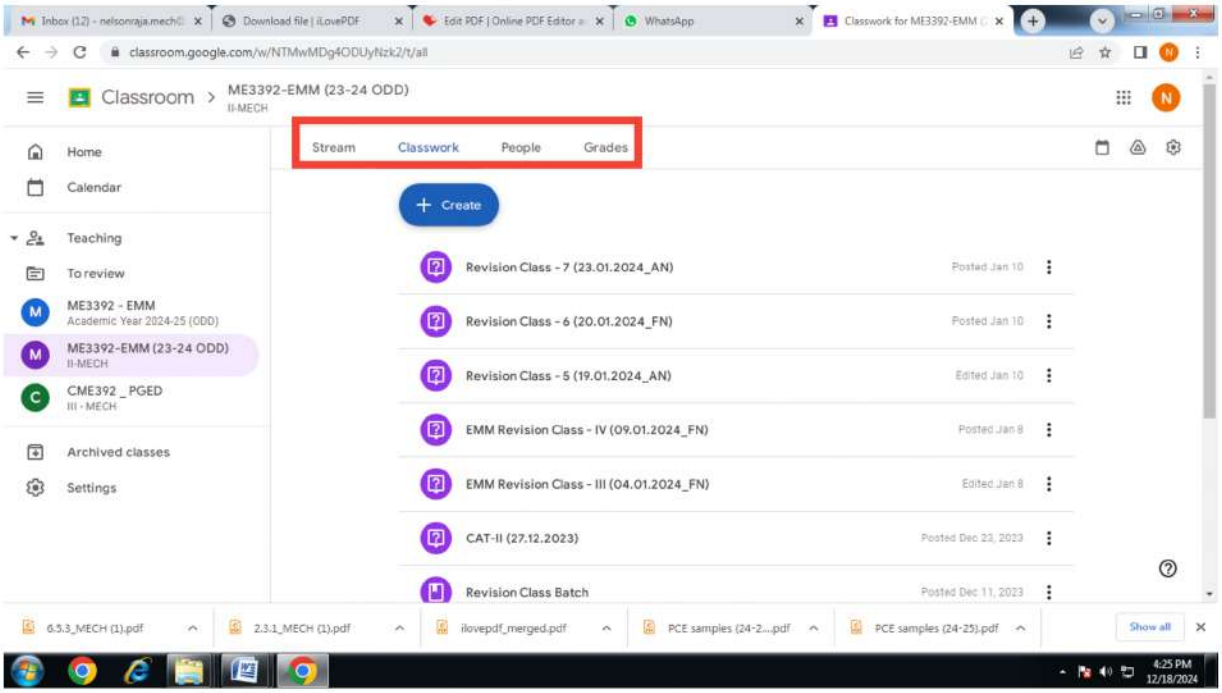

classroom.google.com/c/NTMwMDg4ODUyNzk2
Classroom
ME3392-EMM (23-24 ODD)
II-MECH
Home
Calendar
Teaching
To review
ME3392 - EMM
Academic Year 2024-25 (ODD)
ME3392-EMM (23-24 ODD)
II-MECH
CME392 _ PGED
III - MECH
Archived classes
Settings
Stream
Classwork
People
Grades
Customize
ME3392-EMM (23-24 ODD)
II-MECH
Meet
Generate link
Announce something to your class
Nelson raja S posted a new question: Revision Class - 7 (23.01.2024_AN)
Jan 10
Class code

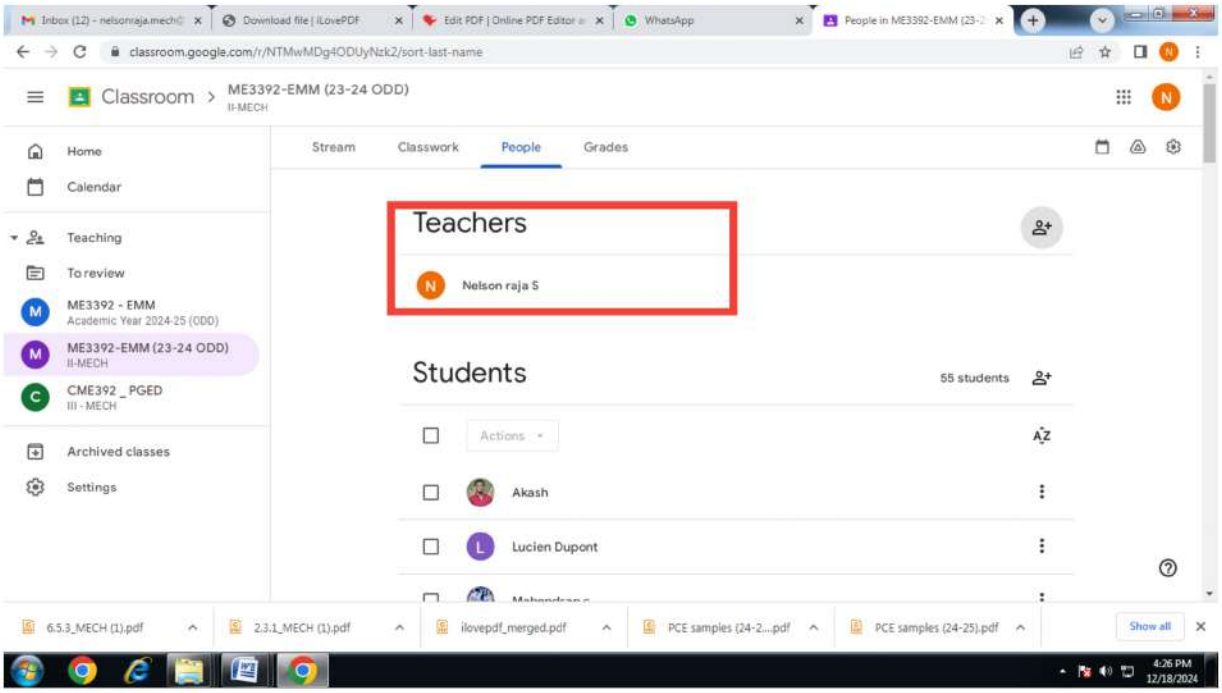

classroom.google.com/w/NTMwMDg4ODUyNzk2/t/all
Classroom
ME3392-EMM (23-24 ODD)
II-MECH
Home
Calendar
Teaching
To review
ME3392 - EMM
Academic Year 2024-25 (ODD)
ME3392-EMM (23-24 ODD)
II-MECH
CME392 _ PGED
III - MECH
Archived classes
Settings
Stream
Classwork
People
Grades
Create
Revision Class - 7 (23.01.2024_AN)
Posted Jan 10
Revision Class - 6 (20.01.2024_FN)
Posted Jan 10
Revision Class - 5 (19.01.2024_AN)
Edited Jan 10
EMM Revision Class - IV (09.01.2024_FN)
Posted Jan 8
EMM Revision Class - III (04.01.2024_FN)
Edited Jan 8
CAT-II (27.12.2023)
Posted Dec 23, 2023
Revision Class Batch
Posted Dec 11, 2023

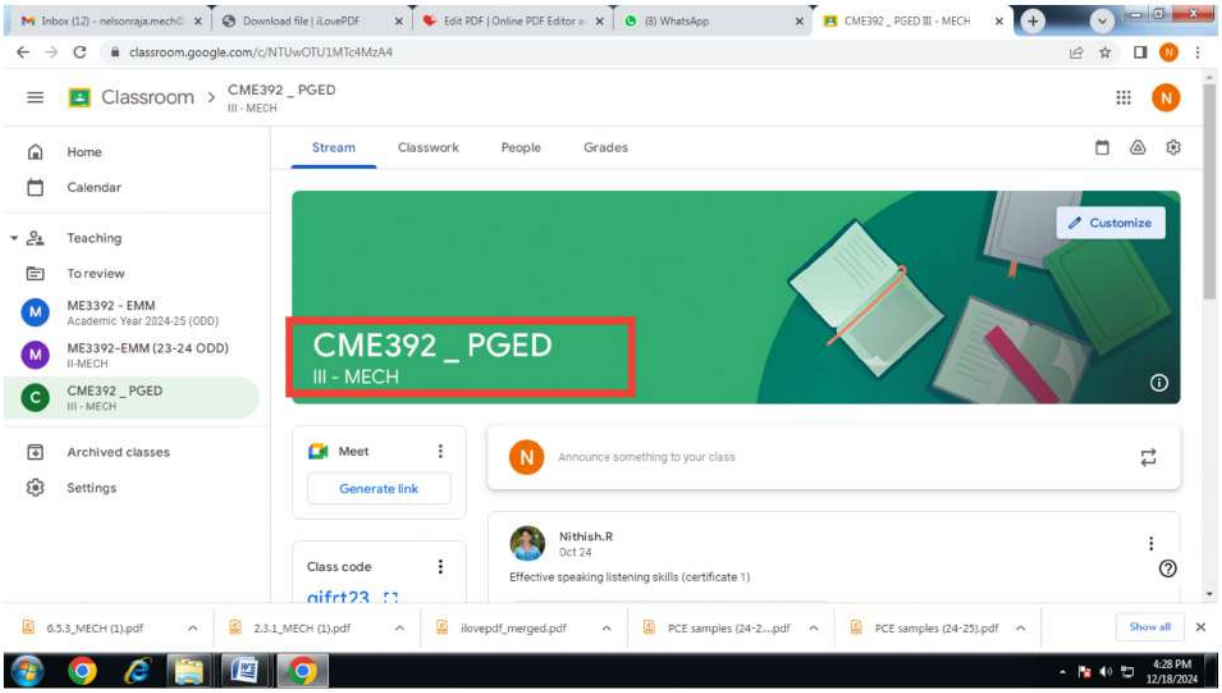

Inbox (12) - nelsonraja.mech
Download file | iLovePDF
Edit PDF | Online PDF Editor
WhatsApp
People in ME3392-EMM (23-2
classroom.google.com/r/NTMwMDg4ODUyNzk2/sort-last-name
Classroom
ME3392-EMM (23-24 ODD)
II-MECH
Home
Calendar
Teaching
To review
ME3392 - EMM
Academic Year 2024-25 (ODD)
ME3392-EMM (23-24 ODD)
II-MECH
CME392 _ PGED
III - MECH
Archived classes
Settings
Stream
Classwork
People
Grades
Teachers
Nelson raja S
Students
55 students
Actions
Akash
Lucien Dupont
6.5.3_MECH (1).pdf
2.3.1_MECH (1).pdf
ilovepdf_merged.pdf
PCE samples (24-2...pdf
PCE samples (24-25).pdf
Show all
4:26 PM
12/18/2024

Inbox (12) - nelsonraja.mech
Download file | iLovePDF
Edit PDF | Online PDF Editor
(8) WhatsApp
CME392 _ PGED III - MECH
classroom.google.com/c/NTUwOTU1MTc4MzA4
Classroom
CME392 _ PGED
III - MECH
Home
Calendar
Teaching
To review
ME3392 - EMM
Academic Year 2024-25 (ODD)
ME3392-EMM (23-24 ODD)
II-MECH
CME392 _ PGED
III - MECH
Archived classes
Settings
Stream
Classwork
People
Grades
Customize
CME392 _ PGED
III - MECH
Meet
Generate link
Announce something to your class
Nithish.R
Oct 24
Effective speaking listening skills (certificate 1)
Class code
6.5.3_MECH (1).pdf
2.3.1_MECH (1).pdf
ilovepdf_merged.pdf
PCE samples (24-2...pdf
PCE samples (24-25).pdf
Show all
4:28 PM
12/18/2024

Quizizz

Quiz Name	Date	Hosted by
Computer integrated manufacturing PCE	Fri Mar 22 2024 11:48 AM	Sabanayagam Sundaram

Average Accuracy	Questions per Attempt	Number of Players
77%	20	8

Overview

#	Question	Question Type	Question Accuracy	Average Time per Question (hh:mm:ss)	Correct	Yet to be graded	Partially correct	Incorrect	Ungraded	Unattempted
1	..... is manufacturing approach of using computers to control the entire production.	Multiple Choice	100%	00:00:18	8	0	0	0	0	0
2	Business integration is concerned with the integration of those functions that....., control and monitor business processes.	Multiple Choice	62%	00:00:19	5	0	0	3	0	0
3	CAM is concerned with ..... of automatic manufacture.	Multiple Choice	75%	00:00:17	6	0	0	2	0	0

4	CAD is a process that uses computers to assist in the creation, ……., analysis, or optimization a product design.	Multiple Choice	88%	00:00:16	7	0	0	1	0	0
5	Business integration is concerned with the integration of those ……. that manage, control and monitor business processes.	Multiple Choice	75%	00:00:16	6	0	0	2	0	0
6	Typically, Computer-integrated manufacturing …….. on closed-loop control processes, based on real time input from sensors.	Multiple Choice	62%	00:00:16	5	0	0	3	0	0
7	Computer-integrated manufacturing (CIM) is the manufacturing approach of ……. Computers to control the entire production process.	Multiple Choice	75%	00:00:20	6	0	0	2	0	0
8	CAD refers to the integration of computers into designed activities by …….. a close coupling between the designer and the computer.	Multiple Choice	88%	00:00:14	7	0	0	1	0	0
9	……. is a process that used computers to assist in the creation, modification, analysis, or optimization a product design.	Multiple Choice	88%	00:00:13	7	0	0	1	0	0
10	……. is responsible for detailed plans for the prodution of a part or an assembly.	Multiple Choice	62%	00:00:22	5	0	0	3	0	0
11	Computer-integrated manufacturing (CIM) is the …….. approach of using computers to control the entire production process.	Multiple Choice	75%	00:00:21	6	0	0	2	0	0
12	What does CIM reply on?	Multiple Choice	88%	00:00:20	7	0	0	1	0	0
13	What is FMS ?	Multiple Choice	75%	00:00:16	6	0	0	2	0	0
14	What does FMS classify (Flexibility manufacturing system) ?	Check Box	88%	00:00:15	7	0	0	1	0	0

15	What is the integration?	Multiple Choice	62%	00:00:19	5	0	0	3	0	0
16	What is the primary benefit of using Computer-Integrated Manufacturing (CIM)?	Multiple Choice	75%	00:00:24	6	0	0	2	0	0
17	Which of the following best describes the role of CAD in manufacturing?	Multiple Choice	75%	00:00:15	6	0	0	2	0	0
18	What does the acronym FMS stand for in the context of manufacturing?	Multiple Choice	62%	00:00:19	5	0	0	3	0	0
19	Which of the following technologies is primarily used in Computer-Integrated Manufacturing (CIM) to enhance automation?	Multiple Choice	88%	00:00:13	7	0	0	1	0	0
20	What is the main purpose of Computer-Aided Design (CAD) in the manufacturing process?	Multiple Choice	75%	00:00:13	6	0	0	2	0	0
			77%	00:05:37	123	0	0	37	0	0

QUIZIZZ

View Player Data

View Time Data

View Summary

Rank	First Name	Last Name	Total Questions Attempted	Accuracy	Score	Correct	Yet to be graded	Partially correct	Incorrect	Ungraded	Unattempted	Total Time Taken	Started At
1	Eraniyan	K	20	100%	20150	20	0	0	0	0	0	00:06:05	Thu 21 Mar 2024,04:34 PM
2	PRAKASH	K	20	100%	21250	20	0	0	0	0	0	00:06:26	Thu 21 Mar 2024,04:03 PM
3	HEMANATHAN	E	20	100%	21940	20	0	0	0	0	0	00:07:21	Thu 21 Mar 2024,04:20 PM
4	sakthi	ganesh	20	100%	20750	20	0	0	0	0	0	00:08:04	Thu 21 Mar 2024,04:23 PM
5	Jegan	.k	20	100%	20040	20	0	0	0	0	0	00:09:28	Thu 21 Mar 2024,09:35 PM
6	Ramprasad	Ramprasad	20	60%	10980	12	0	0	8	0	0	00:03:14	Thu 21 Mar 2024,06:15 PM
7	Bharani	S	20	30%	5720	6	0	0	14	0	0	00:02:14	Thu 21 Mar 2024,04:02 PM
8	02_suryabala	02_suryabala	20	25%	4820	5	0	0	15	0	0	00:02:01	Thu 21 Mar 2024,04:28 PM

Quizizz

Name	Value
Game Started On	Thu 21 Mar 2024
Game Type	Test quiz
Participants	0
Total Attempts	0
Class Accuracy	0%
Game Ends On	Fri 22 Mar 2024,11:48 AM

QUIZIZZ

14/8/24

Staff ic

4/8/24

HoD/Mech

H.O.D
DEPARTMENT OF MECHANICAL ENGINEERING
KINGS COLLEGE OF ENGINEERING
PUNALKULAM